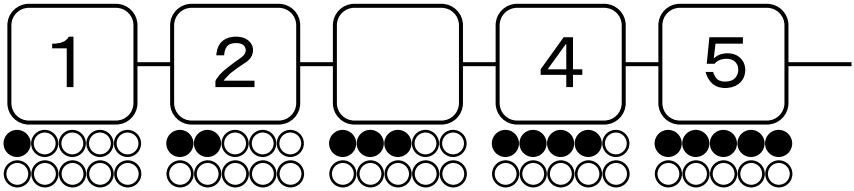

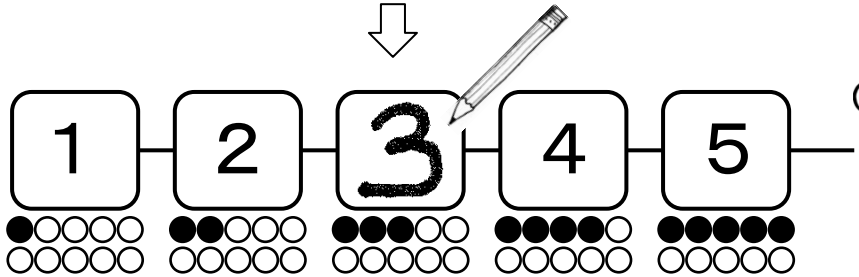

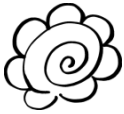

例題 □の数を書きましょう。

数が順番になるように、
□の中に数を書きましょう。

Bien!

問題 □の数を書きましょう。

①

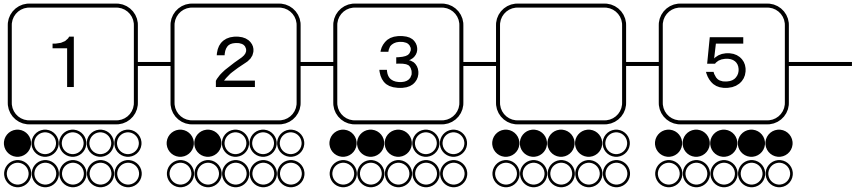

②

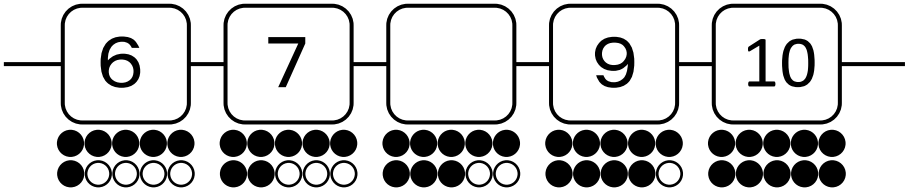

③

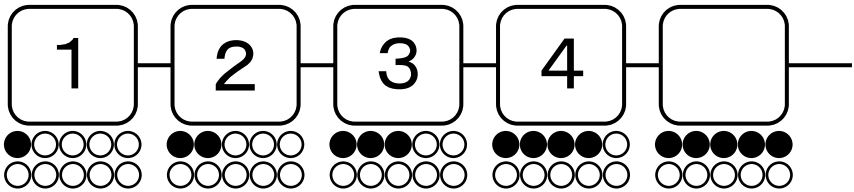

問題 □の数を書きましょう。

④

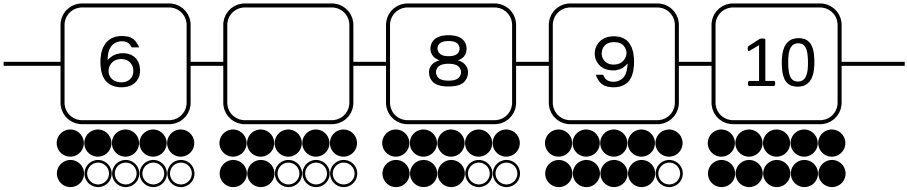

⑤

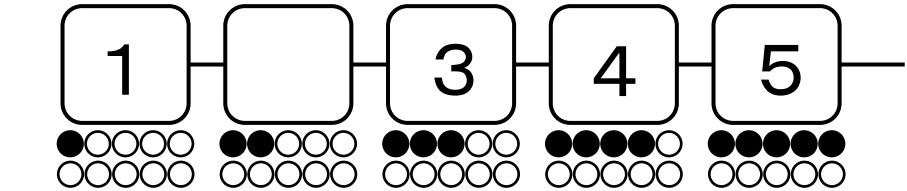

⑥

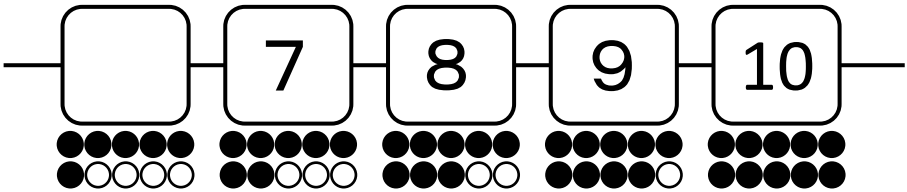

⑦

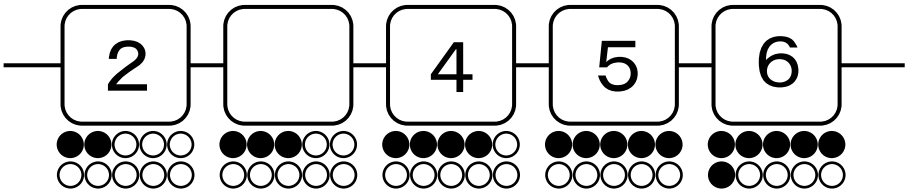

⑧

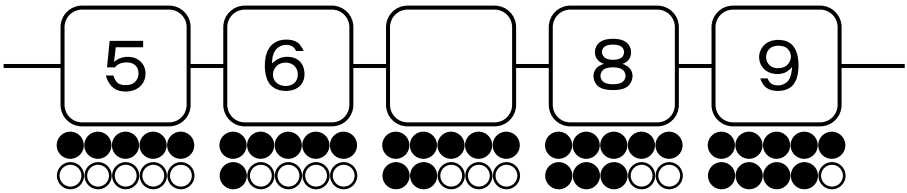

⑨

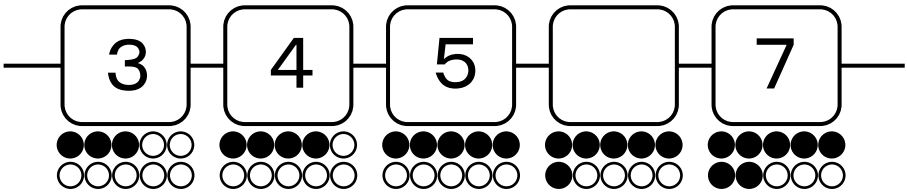

問題 □の数を書きましょう。

⑩

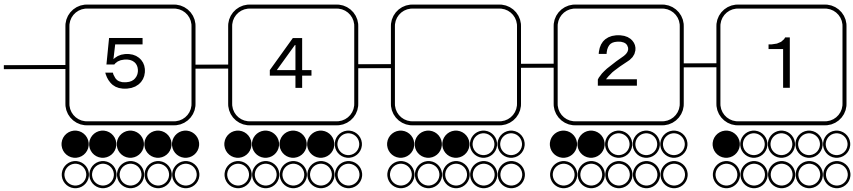

⑪

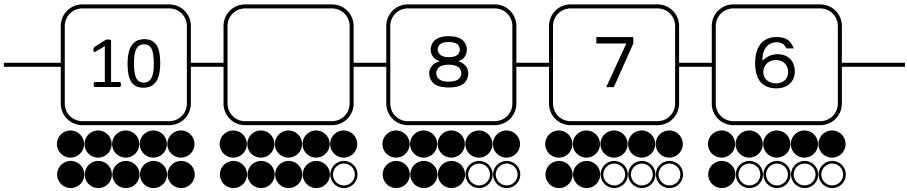

⑫

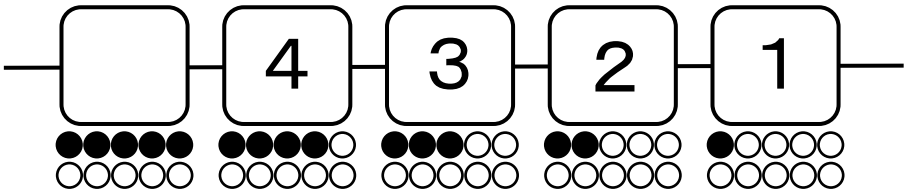

⑬

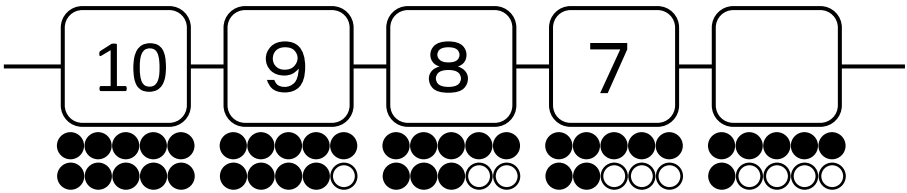

⑭

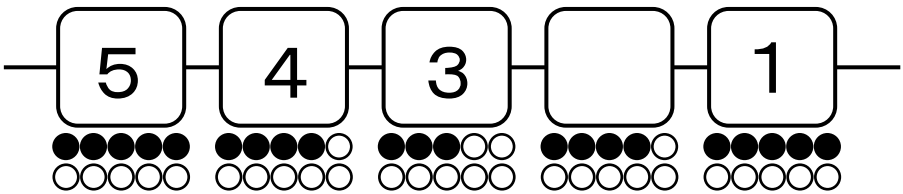

⑮

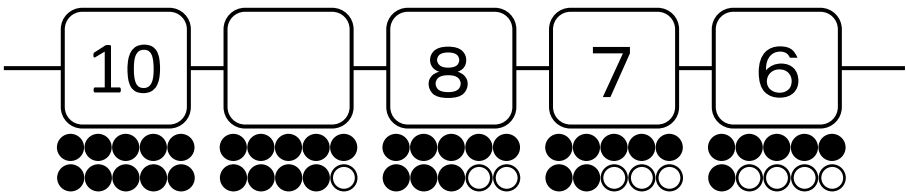

問題 □の数を書きましょう。

⑯

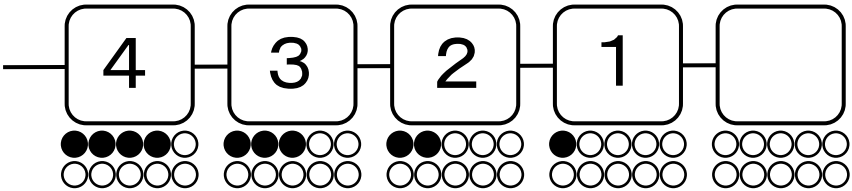

⑰

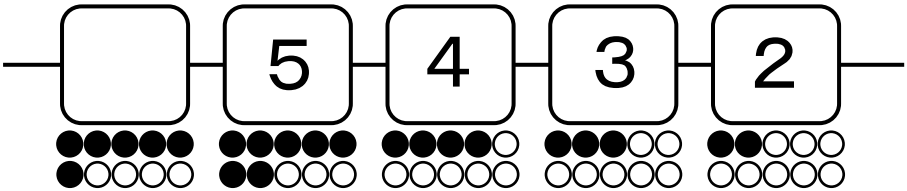

⑱

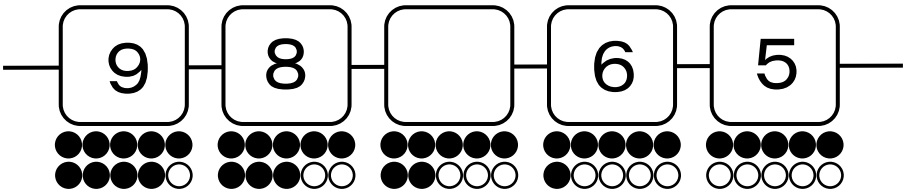

⑲

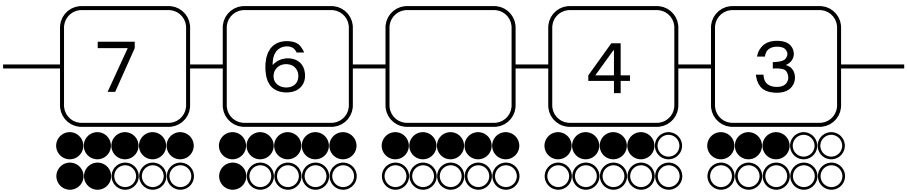

⑳

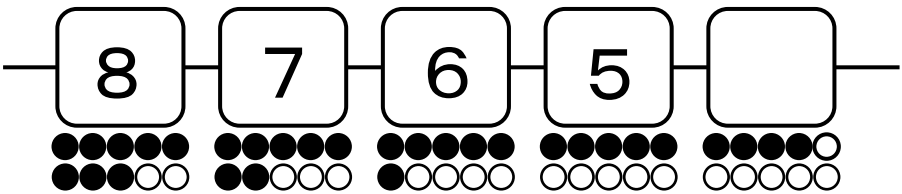

㉑

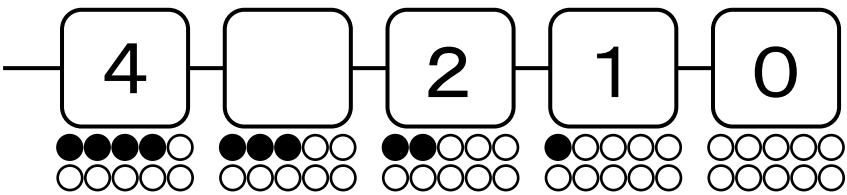

問題 □の数を書きましょう。

㉒

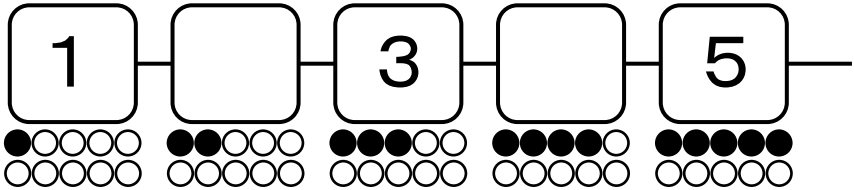

㉓

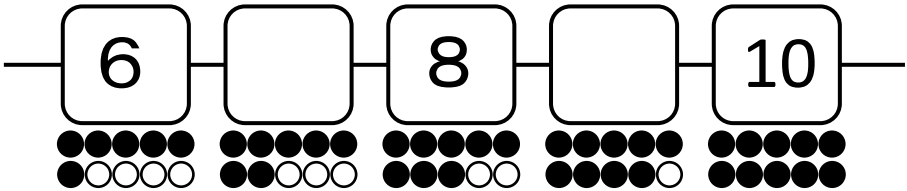

㉔

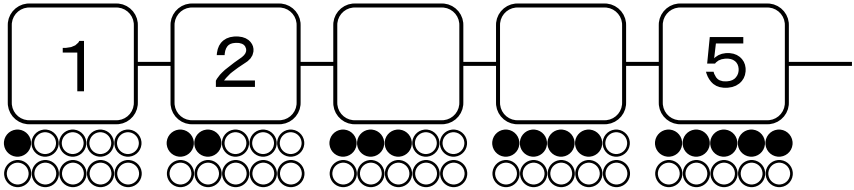

㉕

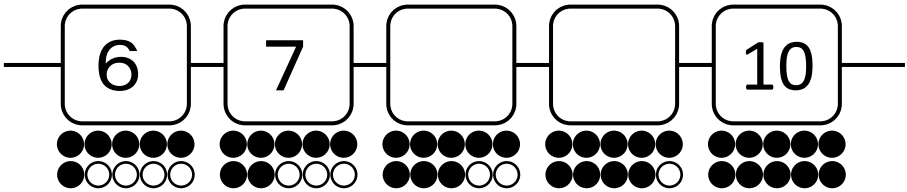

㉖

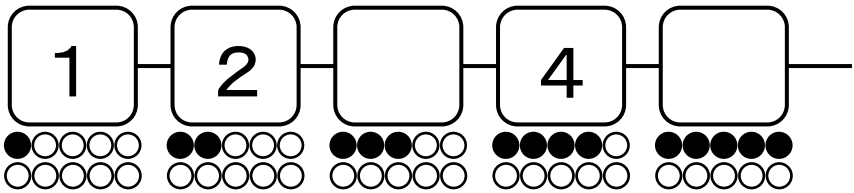

㉗

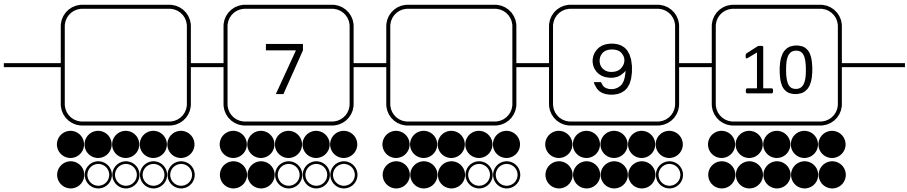

問題 □の数を書きましょう。

① 1 □ 3 4 5

② 6 7 □ 9 10

③ 1 2 3 □ 5

④ 6 7 8 □ 10

⑤ □ 2 3 4 5

⑥ 6 7 8 9 □

⑦ 1 2 □ 4 5

⑧ 6 □ 8 9 10

問題 □の数を書きましょう。

⑨ 2 □ 4 5 6

⑩ 4 5 □ 7 8

⑪ □ 2 3 4 5

⑫ 3 4 □ 6 7

⑬ 5 6 7 □ 9

⑭ 1 2 3 4 □

⑮ 2 3 4 □ 6

⑯ 6 7 8 9 □

問題 □の数を書きましょう。

⑰ 5 4 3 2 □

⑱ □ 9 8 7 6

⑲ 5 4 □ 2 1

⑳ 10 9 □ 7 6

㉑ 5 □ 3 2 1

㉒ 10 9 8 □ 6

㉓ 5 4 3 □ 1

㉔ 10 □ 8 7 6

問題 □の数を書きましょう。

㉕ 8 7 6 5 □

㉖ 4 □ 2 1 0

㉗ 6 □ 4 3 2

㉘ □ 8 7 6 5

㉙ 7 6 5 □ 3

㉚ 4 3 2 □ 0

㉛ 8 7 □ 5 4

㉜ 6 5 □ 3 2

問題 □の数を書きましょう。

㉝ 1 □ □ 4 5

㉞ 6 □ 8 □ 10

㉟ □ 2 □ 4 5

㊱ 6 7 8 □ □

㊲ 8 7 □ □ 4

㊳ 2 □ □ 5 6

㊴ 9 8 □ 6 □

㊵ 10 □ □ 7 6