T٠٦_S٠٥

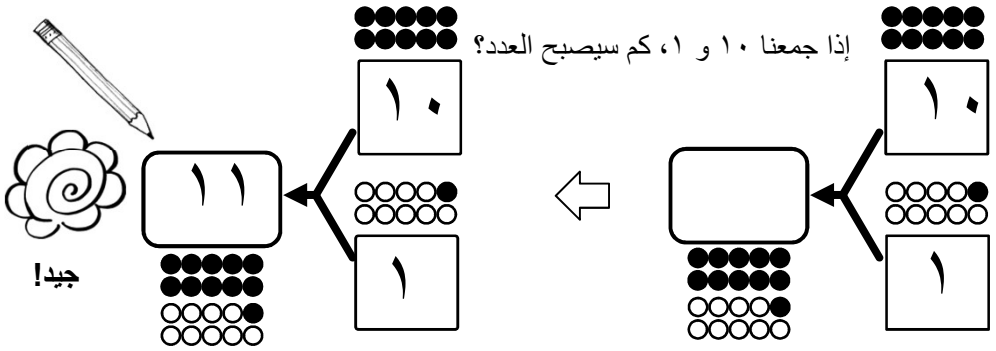

مثال دعونا نكتب العدد المُنطبق داخل ☐

إذا جمعنا ١٠ و ١، كم سيصبح العدد؟

السؤال دعونا نكتب العدد المُنطبق داخل ☐

(١)

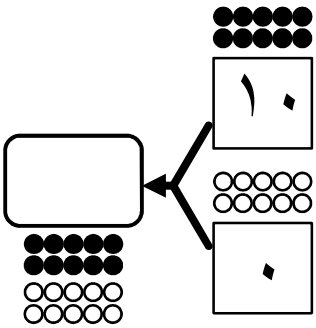

(٢)

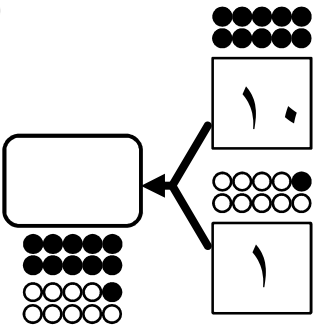

(٣)

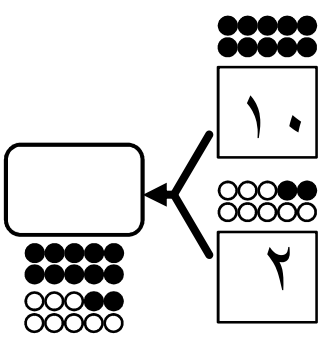

(٤)

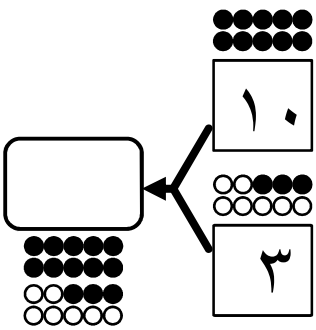

(٥)

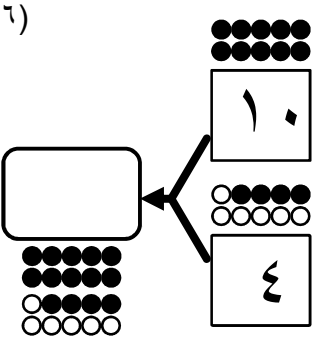

(٦)

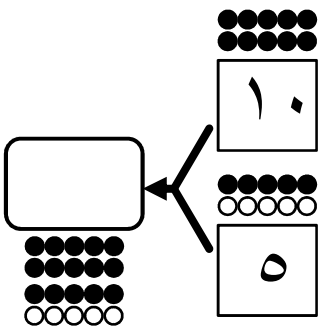

T٠٦_S٠٥

السؤال دعونا نكتب العدد المُنطبق داخل ☐

(٧) ١٠ ٦ ☐

(٨) ١٠ ٧ ☐

(٩) ١٠ ٨ ☐

(١٠) ١٠ ٩ ☐

(١١)

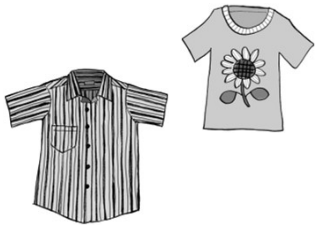

١٠ ١٠ ☐

(١٢) ١٠ ٠ ☐

(١٣) ١٠ ١ ☐

(١٤) ١٠ ٢ ☐

(١٥) ١ ٣ ☐

(١٦) ١٠ ٤ ☐

(١٧) ١٠ ٥ ☐

T٠٦_S٠٥

السؤال دعونا نكتب العدد المُنطبق داخل ☐

(١٨) ١٠ ٦ ☐

(١٩) ١٠ ٧ ☐

(٢٠) ١٠ ٨ ☐

(٢١) ١٠ ٩ ☐

(٢٢)

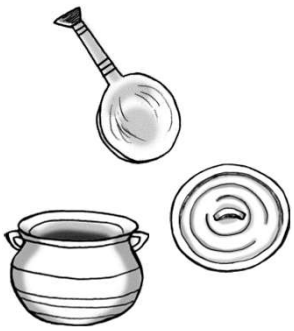

١٠ ١٠ ☐

(٢٣) ١٠ ٤ ☐

(٢٤) ١٠ ٦ ☐

(٢٥) ١٠ ٥ ☐