1 - 1 How Many?

Numbers to Five (1)

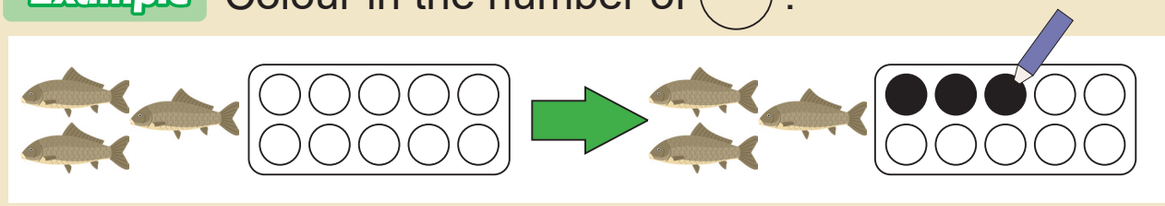

Example Colour in the number of ◯ .

1

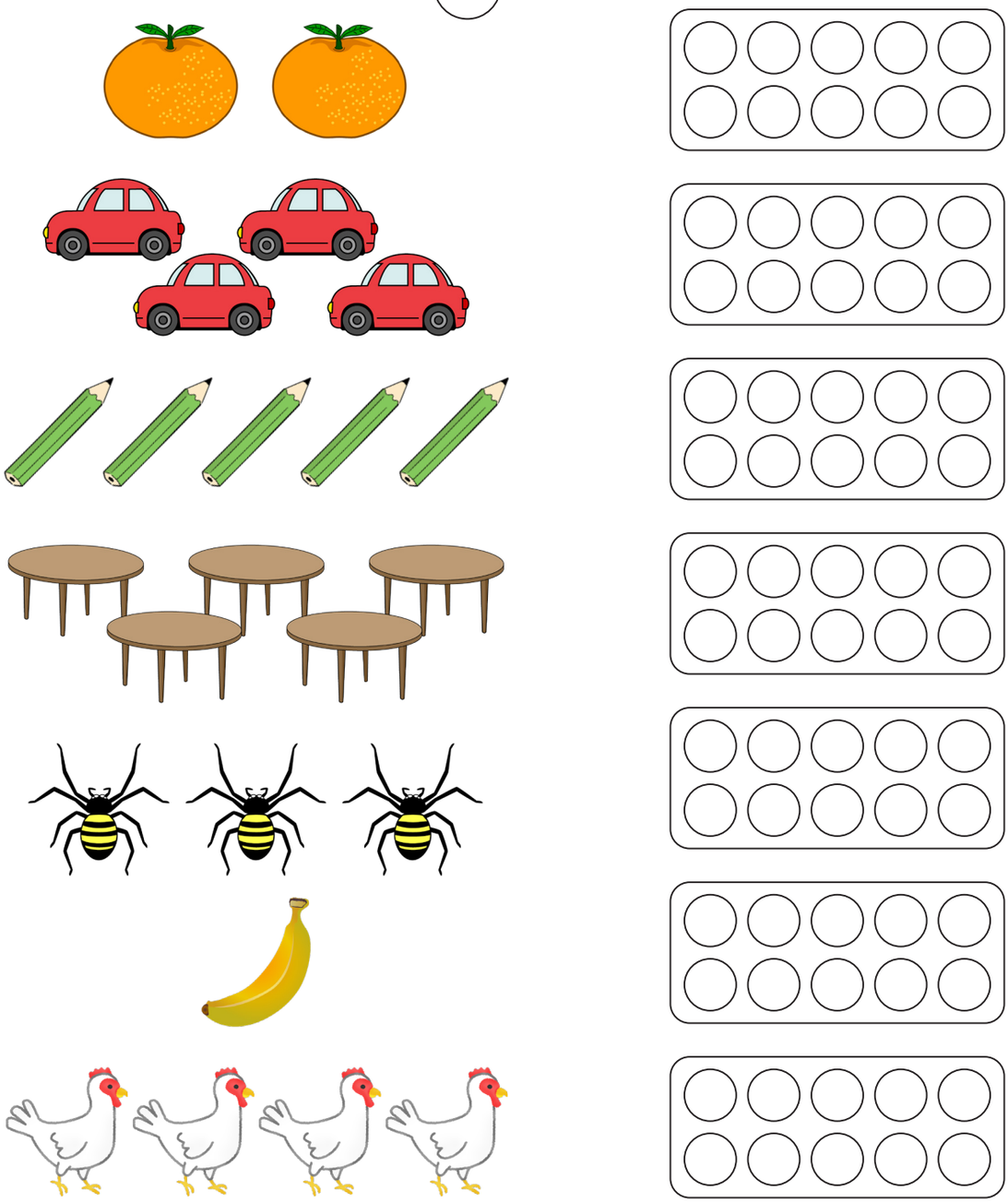

Colour in the number of ◯ .

JICA_1年_本誌_P002-017.indd 2 2022/02/25 12:49:18

2 Colour in the number of ◯ .

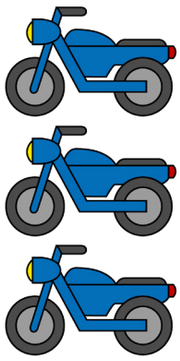

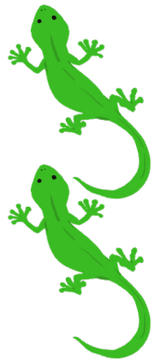

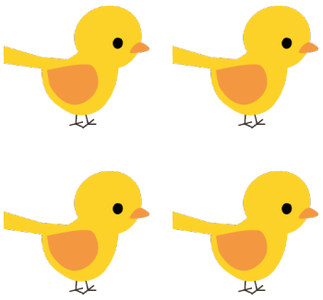

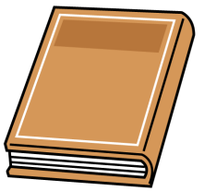

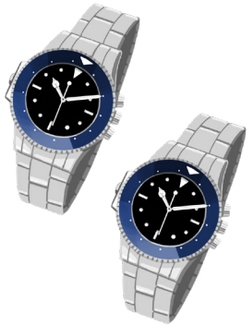

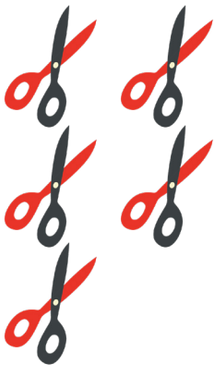

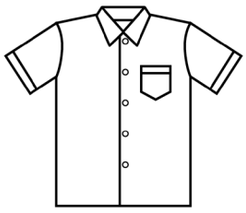

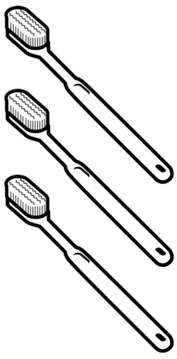

JICA_1年_本誌_P002-017.indd 3 2022/02/25 12:49:20

1 - 2 How Many?

Numbers to Five (2)

Example Write the number and read it.

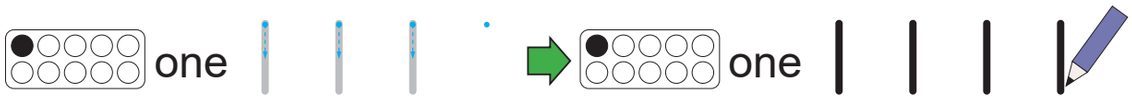

Write the numbers and read them.

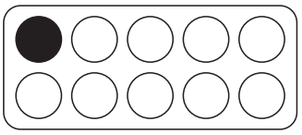

one

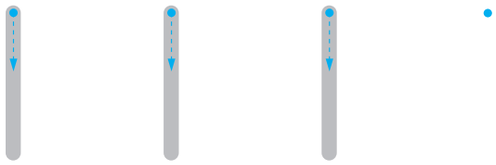

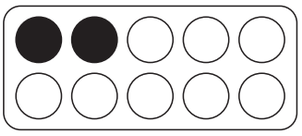

two

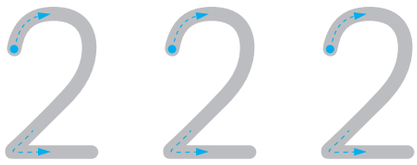

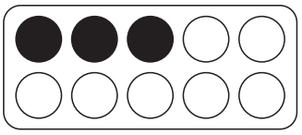

three

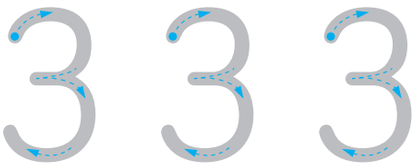

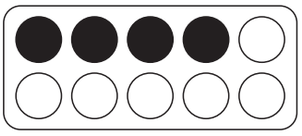

four

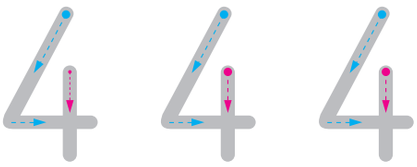

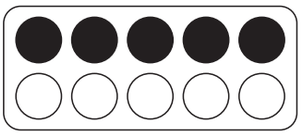

five

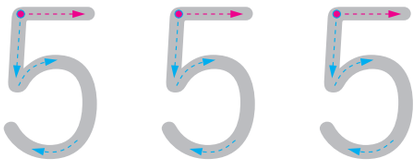

JICA_1年_本誌_P002-017.indd 4 2022/02/25 12:49:20

1 - 3 How Many?

Numbers to Five (3)

Example Connect the same numbers with a line.

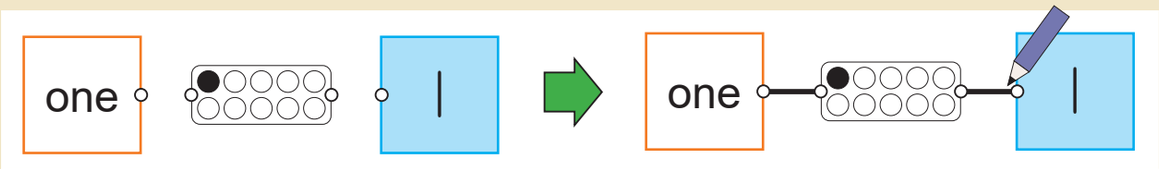

Connect the same numbers with a line.

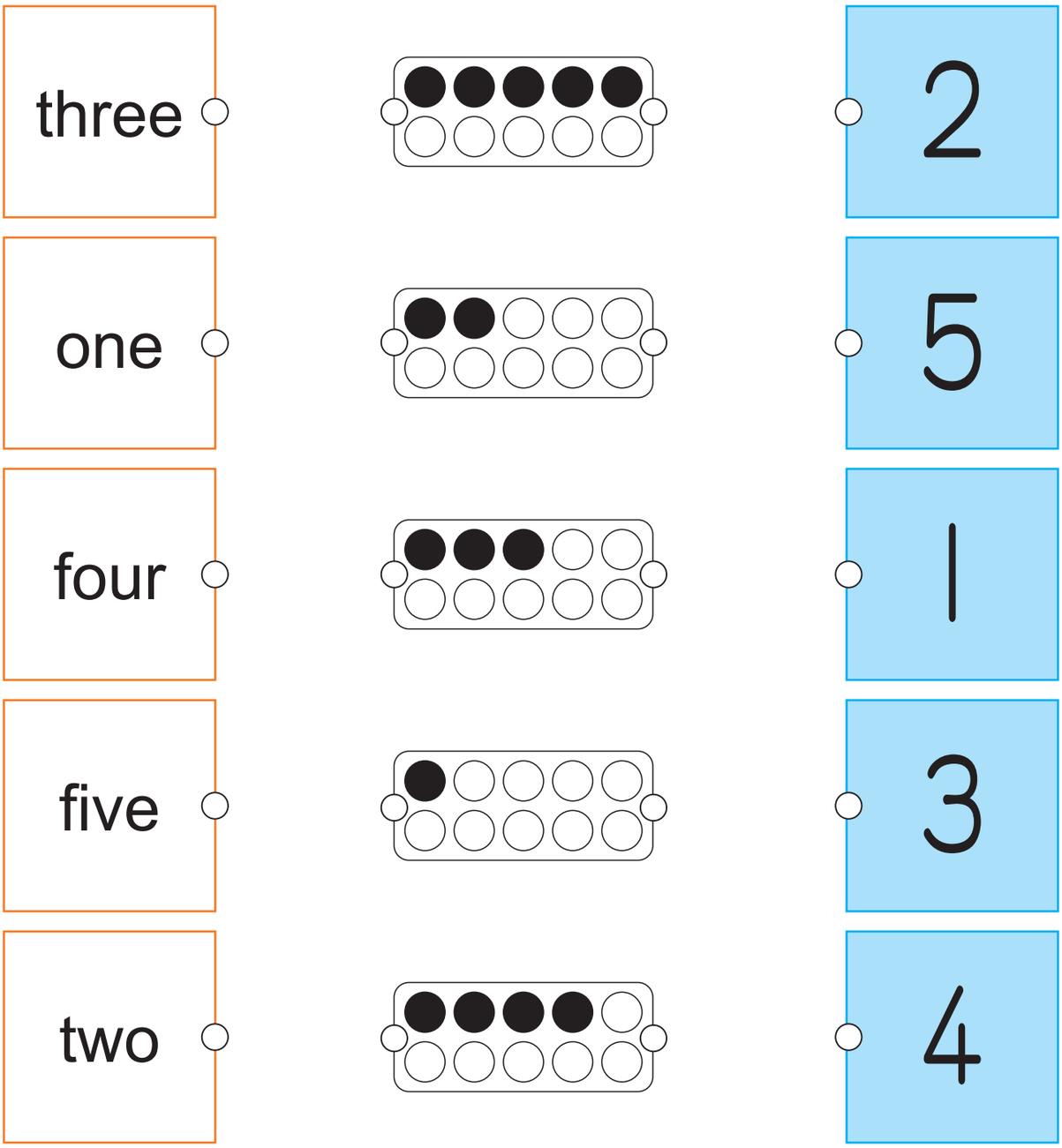

JICA_1年_本誌_P002-017.indd 5 2022/02/25 12:49:20

1 - 4 How Many?

Numbers from Six to Ten (1)

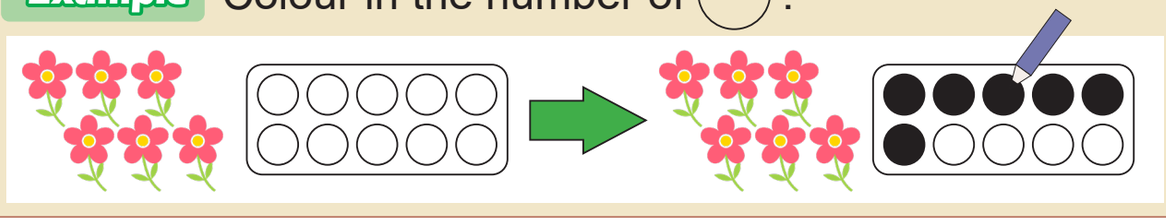

Example Colour in the number of ◯ .

1

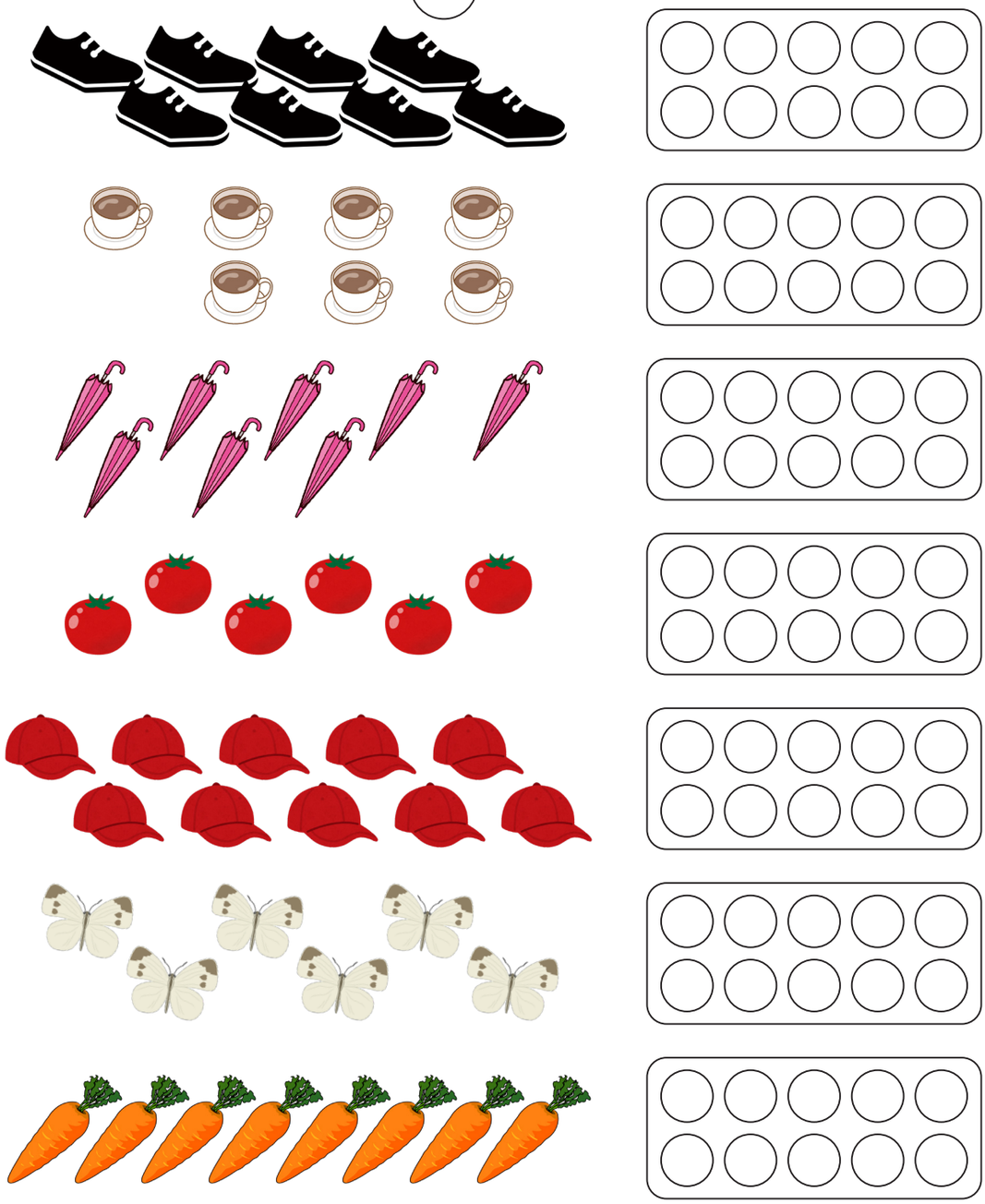

Colour in the number of ◯ .

JICA_1年_本誌_P002-017.indd 6 2022/02/25 12:49:25

2 Colour in the number of ◯ .

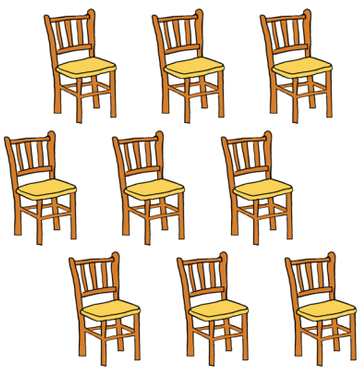

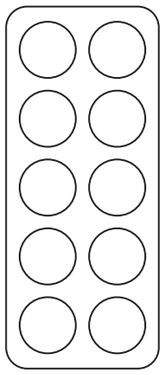

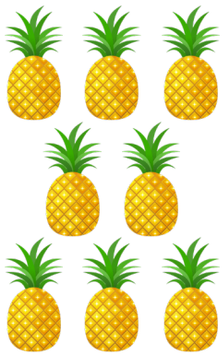

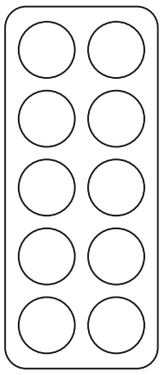

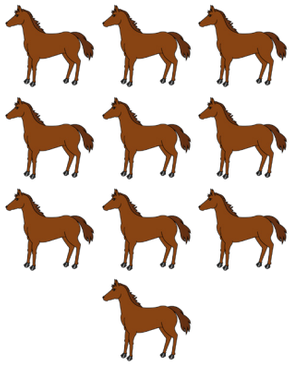

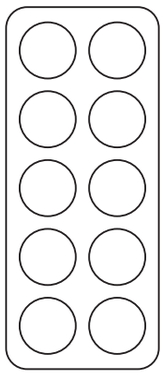

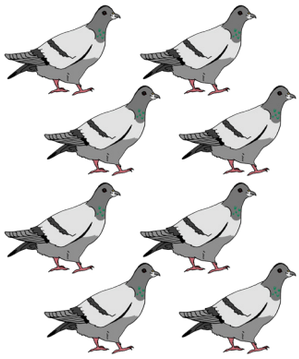

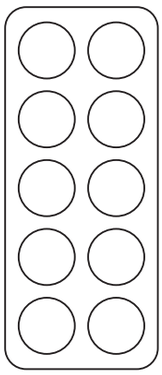

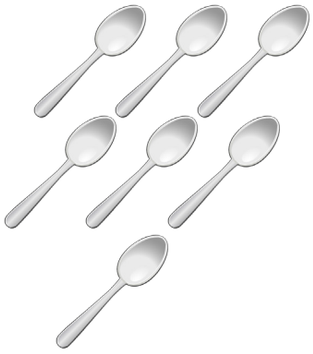

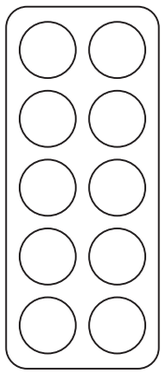

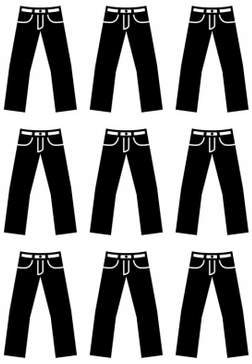

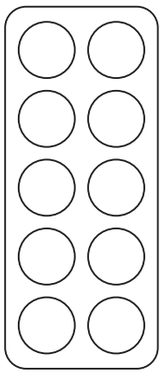

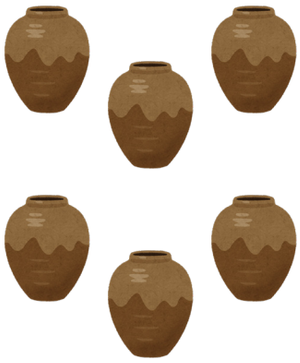

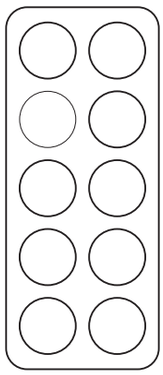

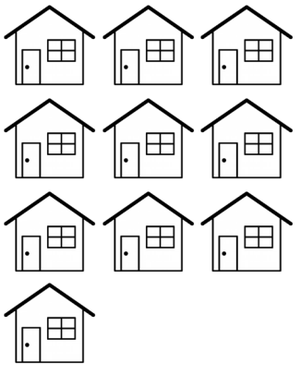

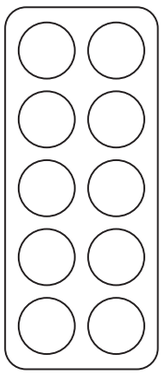

JICA_1年_本誌_P002-017.indd 7 2022/02/25 12:49:29

1 - 5 How Many?

Numbers from Six to Ten (2)

Example Write the number and read it.

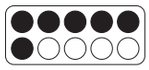 six 6 6 6 → 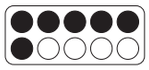 six 6 6 6 6

Write the numbers and read them

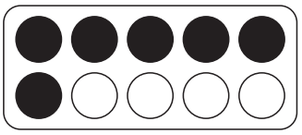

six 6 6 6

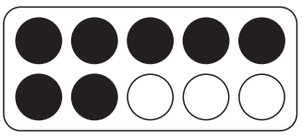

seven 7 7 7

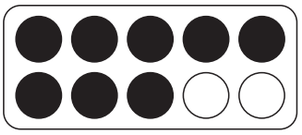

eight 8 8 8

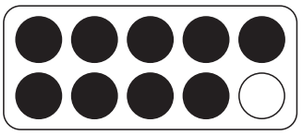

nine 9 9 9

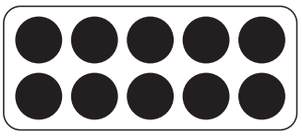

ten 10 10 10

JICA_1年_本誌_P002-017.indd 8 2022/02/25 12:49:29

1 - 6 How Many?

Numbers from Six to Ten (3)

Example Connect the same numbers with a line.

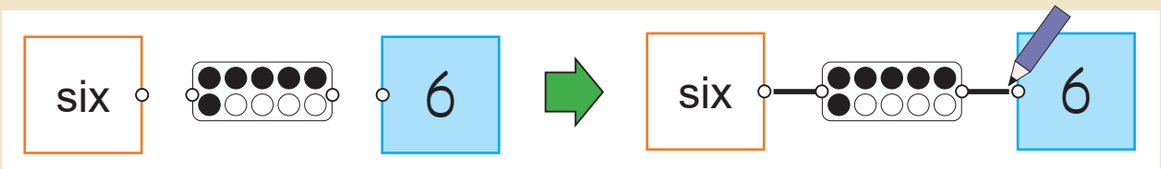

Connect the same numbers with a line.

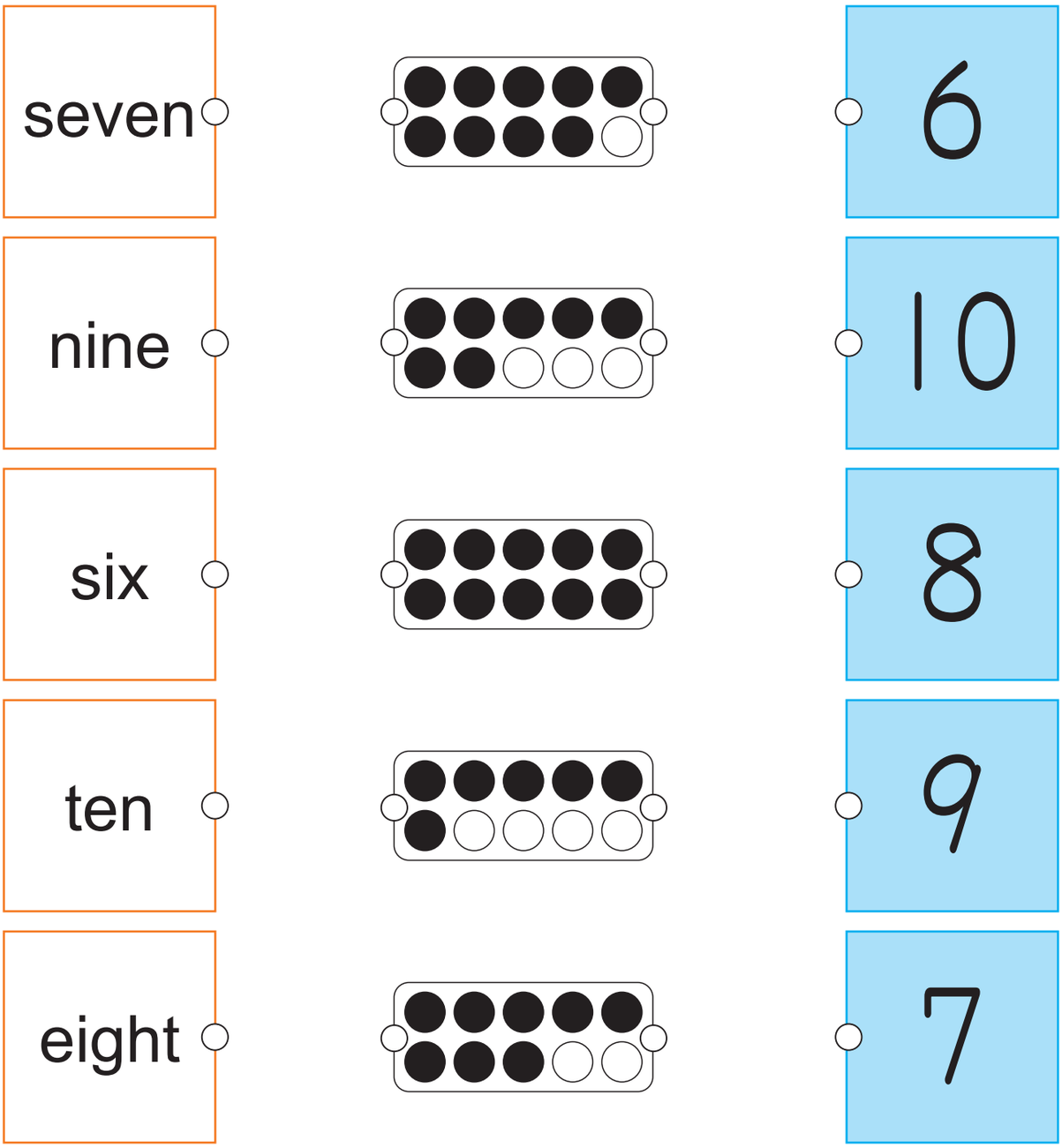

JICA_1年_本誌_P002-017.indd 9 2022/02/25 12:49:30

1 - 7 How Many?

Numbers to Ten (1)

Example Colour in the number of ◯.
Write the number in the □.

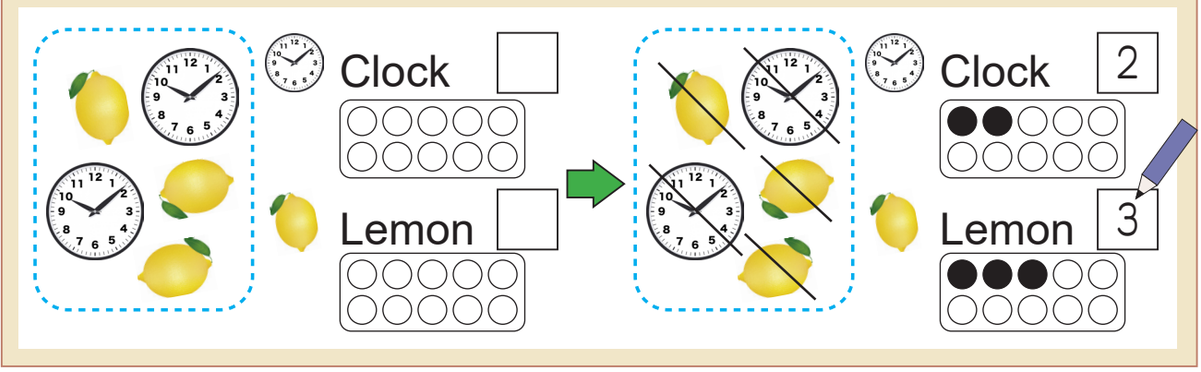

Colour in the number of ◯. Write the number in the □.

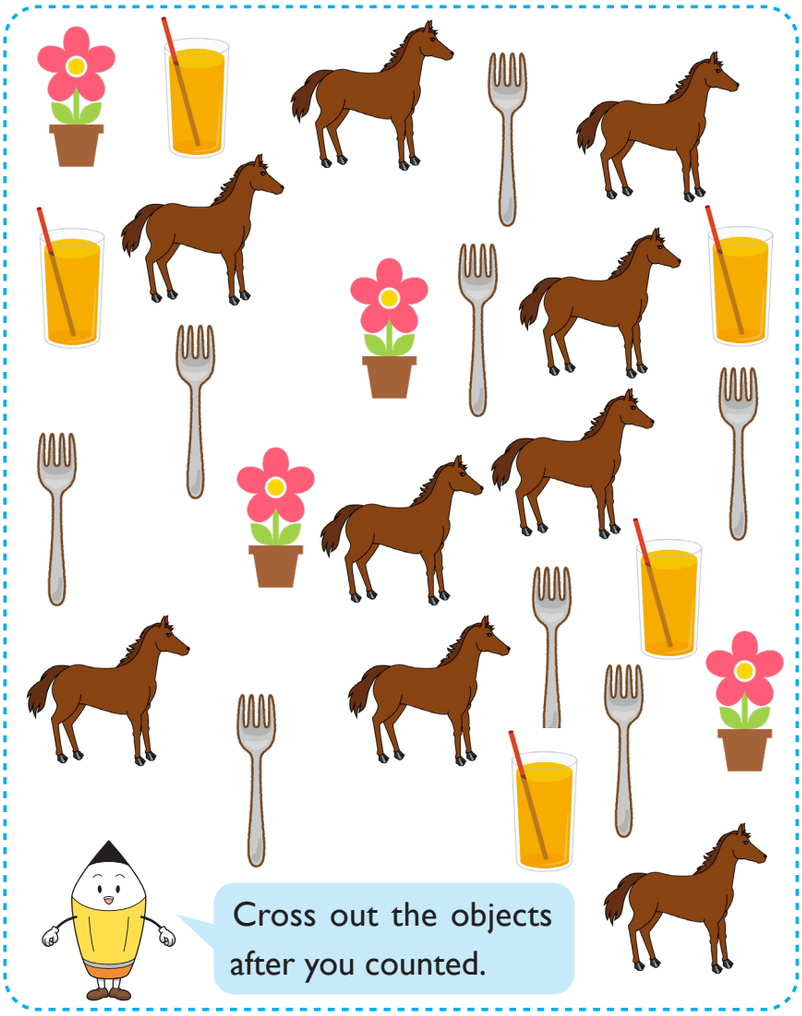

Flowers □

Forks □

Horses □

Juice □

JICA_1年_本誌_P002-017.indd 10 2022/02/25 12:49:33

1 - 8 How Many?

Numbers to Ten (1)

Example Write the numbers in the ☐.

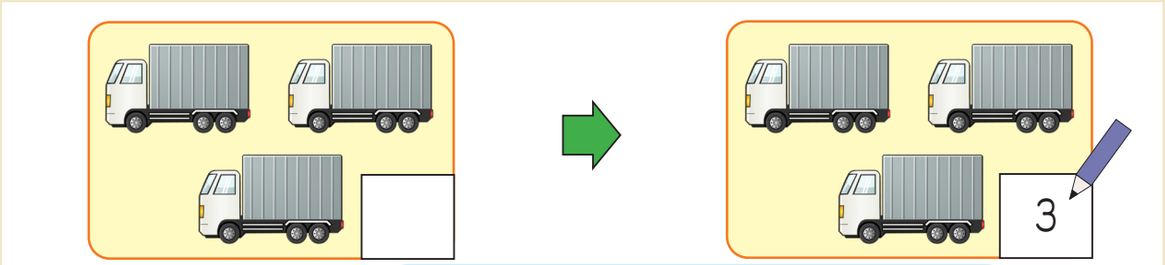

Find the answer by counting the objects.

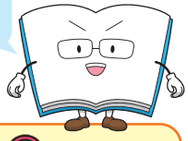

Write the number in ☐.

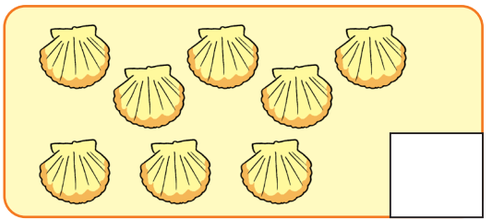

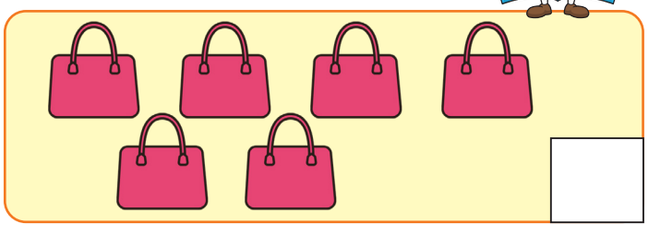

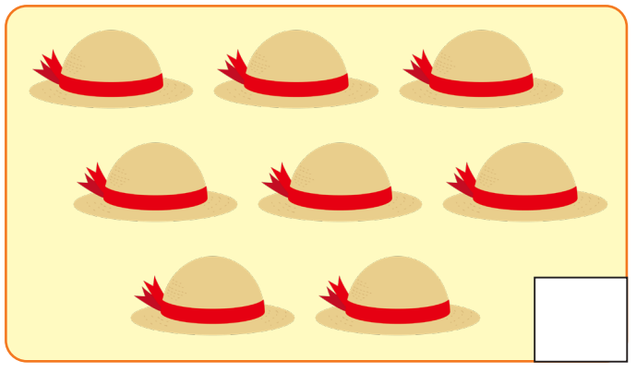

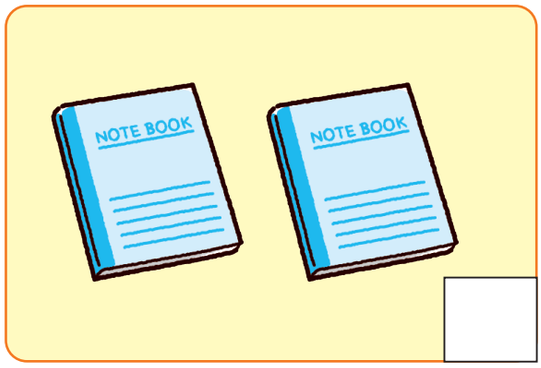

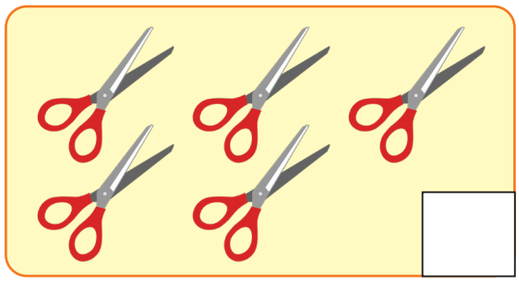

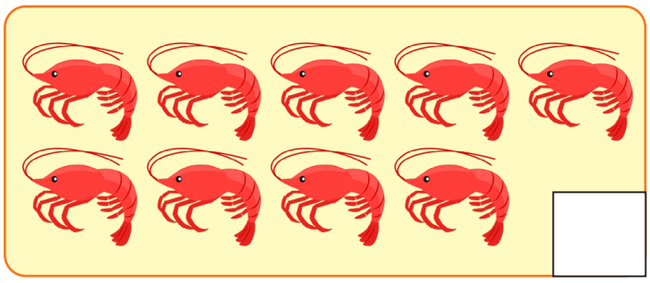

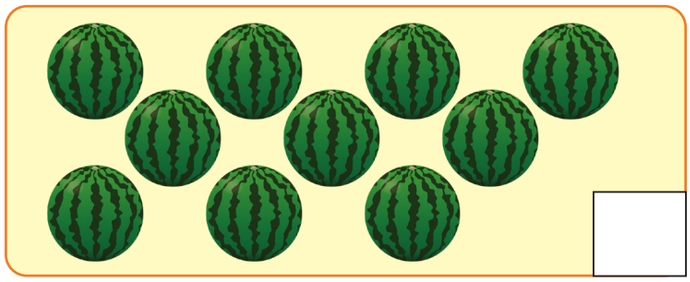

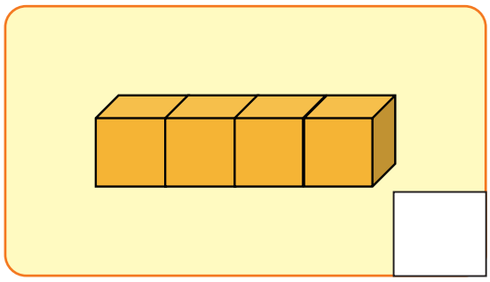

JICA_1年_本誌_P002-017.indd 11 2022/02/25 12:49:36

1 - 9 How Many?

Numbers to Ten (3)

Example Which has more? Put a ✓ in the □.

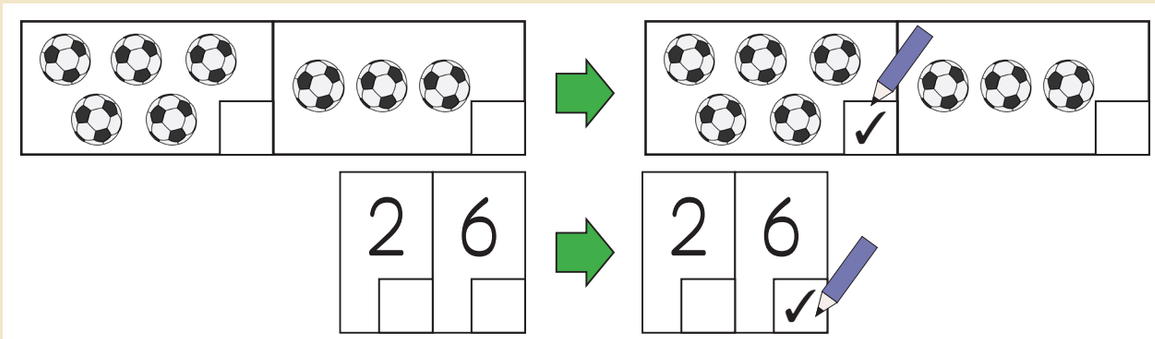

Which has more? Put a ✓ in the □.

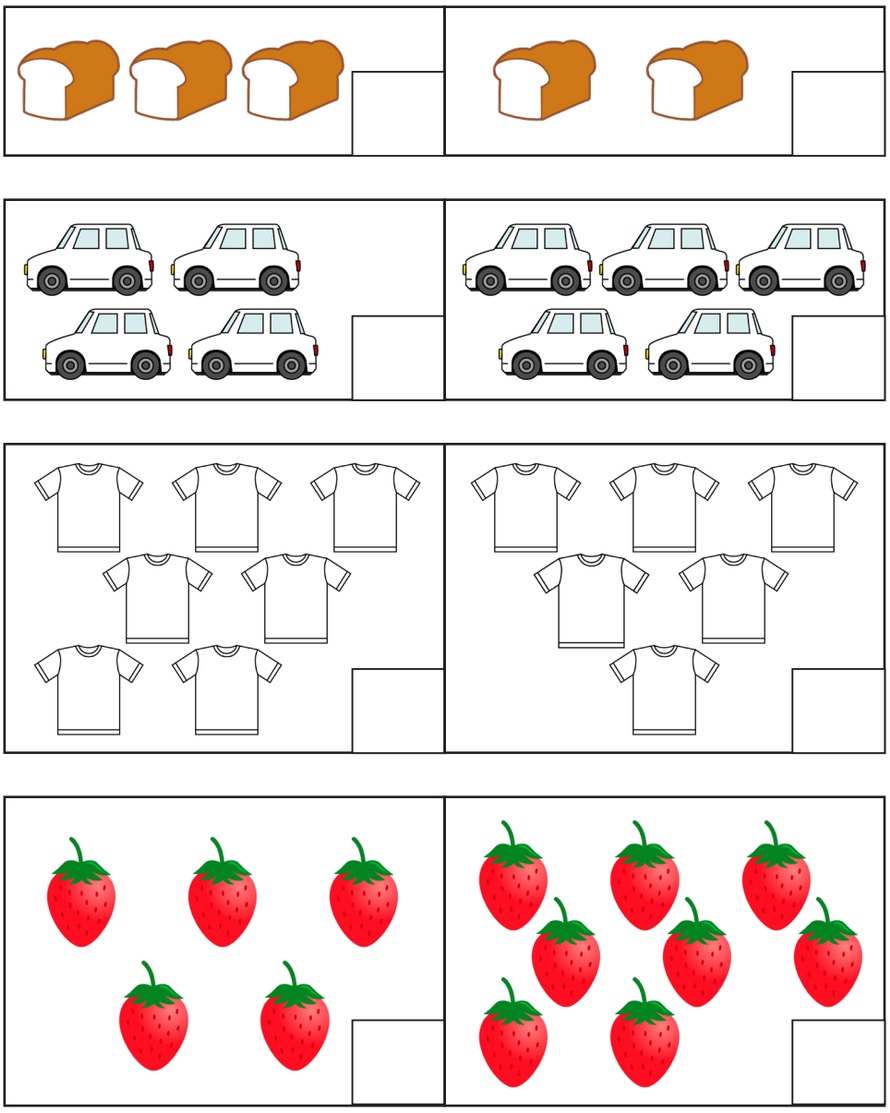

7	3
4	6
8	5
3	2

JICA_1年_本誌_P002-017.indd 12 2022/02/25 12:49:40

1 – 10 How Many?

Counting (1)

Example Count and write the numbers in the blank.

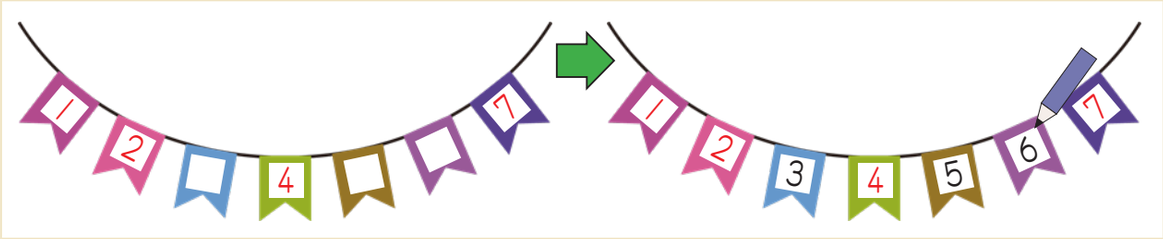

Count and write the numbers in the blank.

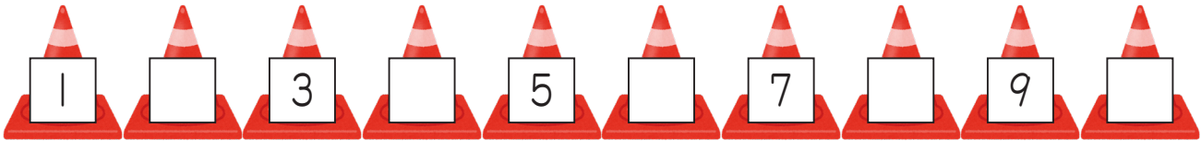

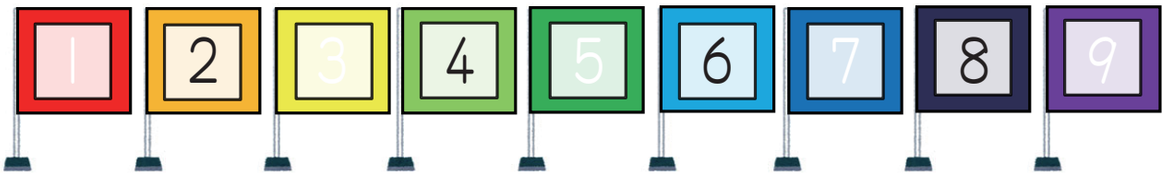

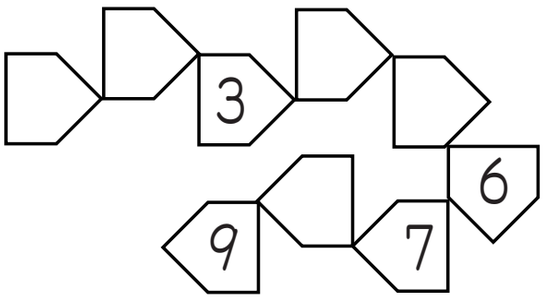

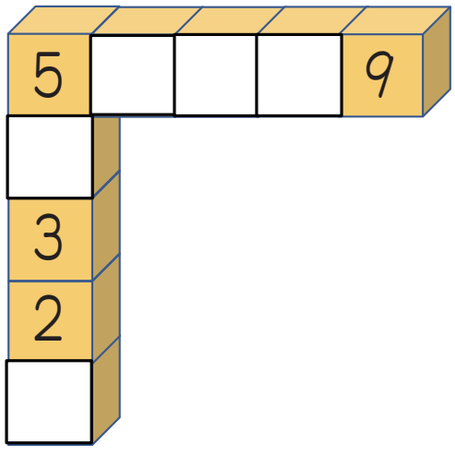

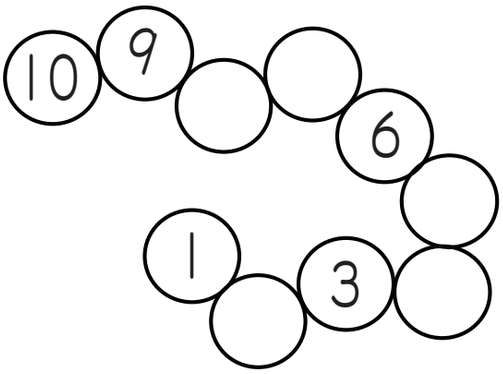

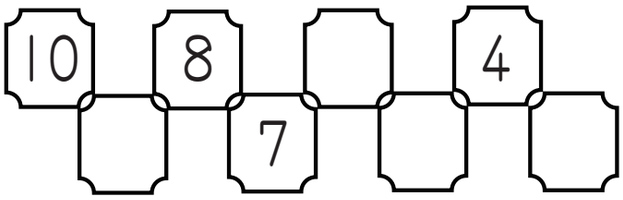

JICA_1年_本誌_P002-017.indd 13 2022/02/25 12:49:41

1 - 11 How Many?

Counting (2)

Example Count and write the numbers in the blank.

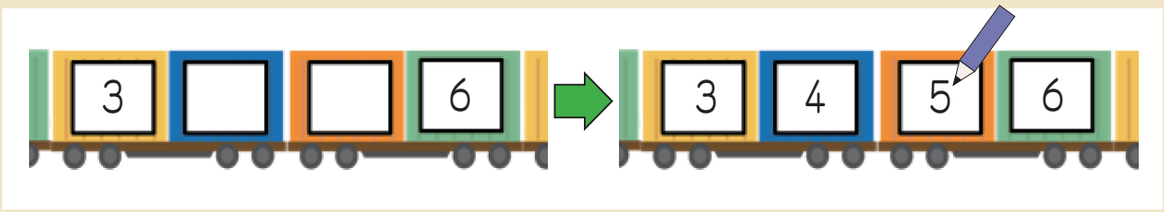

Count and write the numbers in the blank.

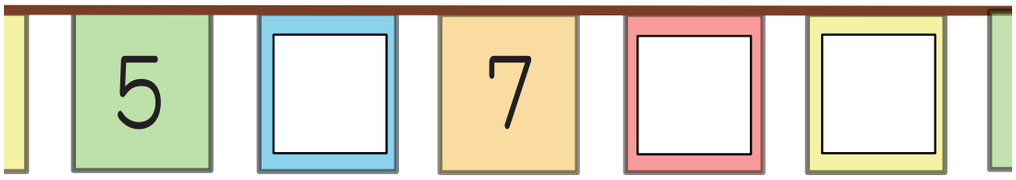

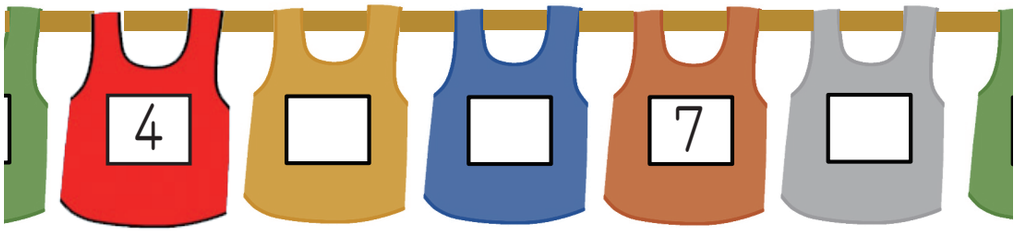

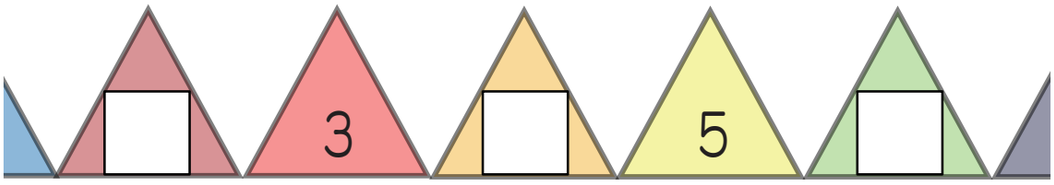

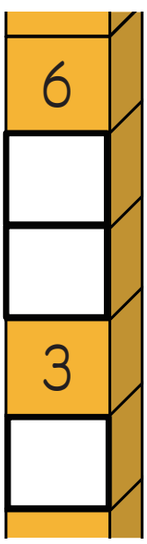

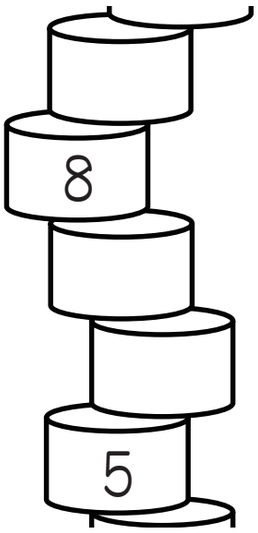

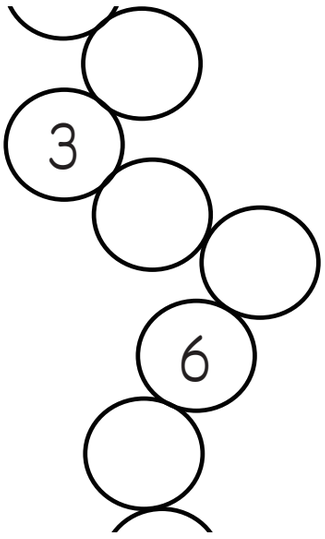

JICA_1年_本誌_P002-017.indd 14 2022/02/25 12:49:42

1 - 12 How Many?

Zero

1

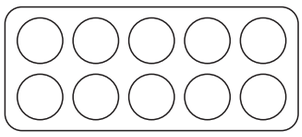

Write the number and read it.

zero 0 0 0 0

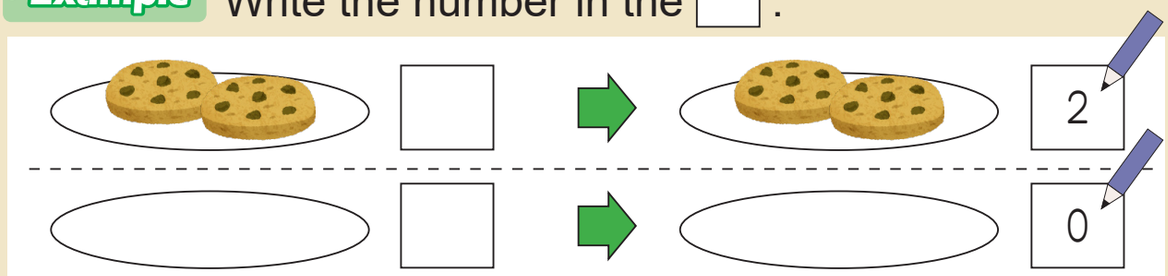

Example Write the number in the □.

2

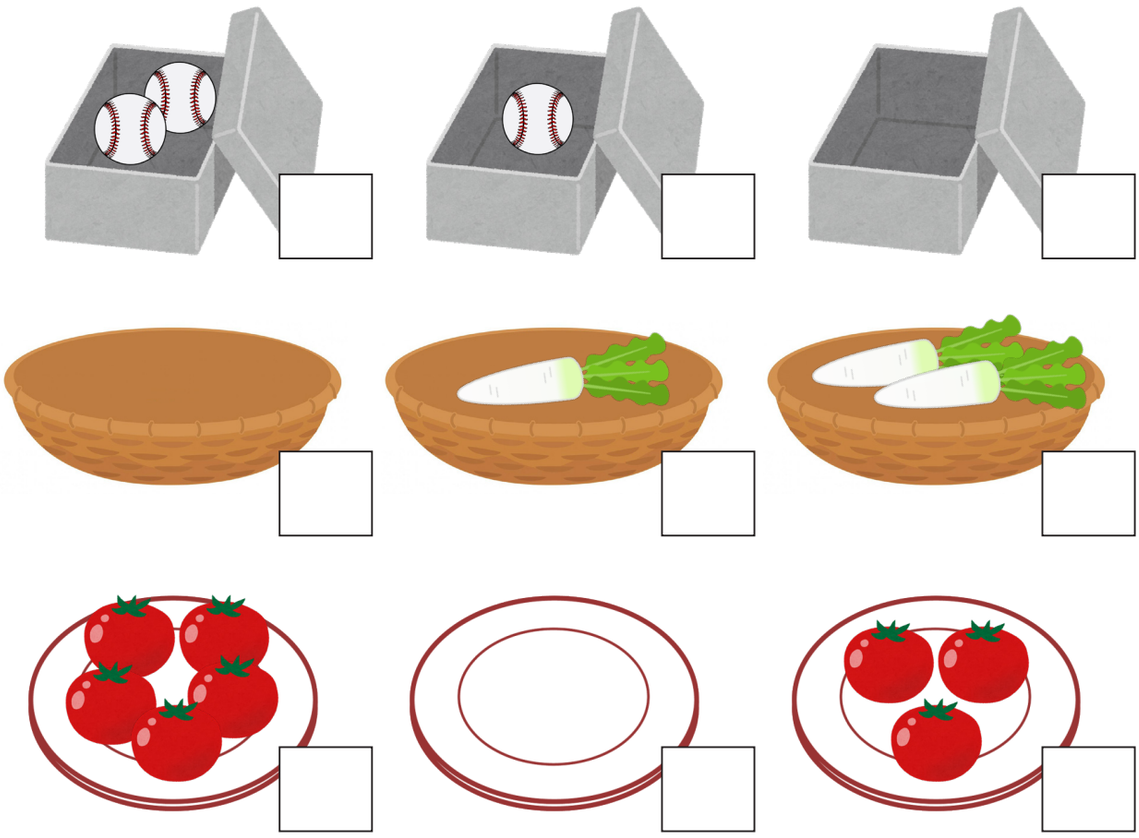

Write the numbers in the □.

JICA_1年_本誌_P002-017.indd 15 2022/02/25 12:49:45

1 - 13 How Many? Review

1

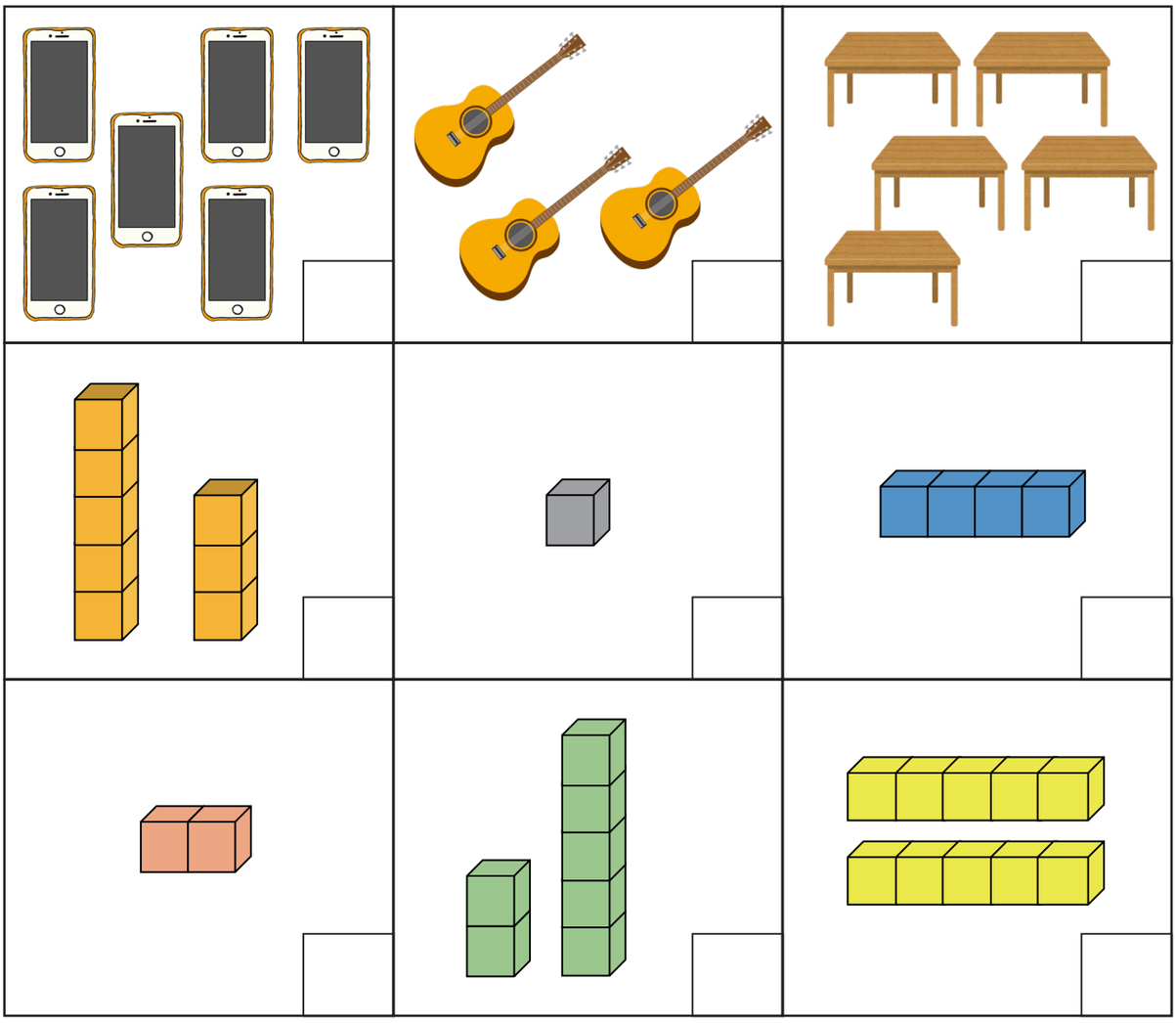

Write the numbers in the □.

2 Write the numbers in the □.

□ seven	□ one	□ four	□ nine
□ six	□ two	□ eight	□ five

JICA_1年_本誌_P002-017.indd 16 2022/02/25 12:49:48

3 Which has more? Put a ✓ in the ☐.

1	5	3	8	9	6	7	2
4	2	5	6	3	4	8	6

4 Count and write the numbers in the ☐.

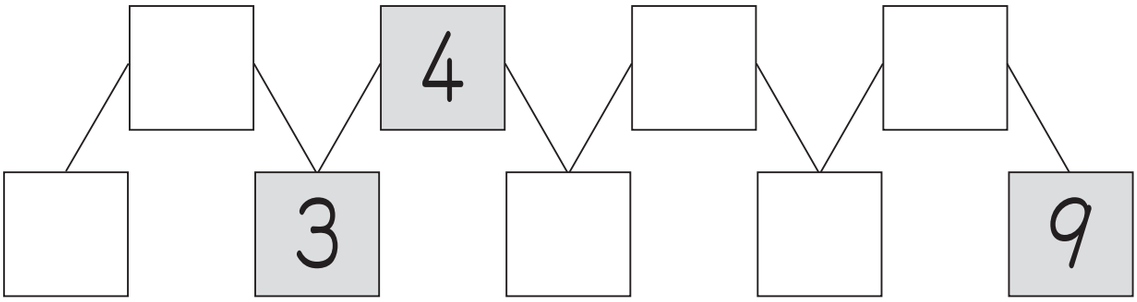

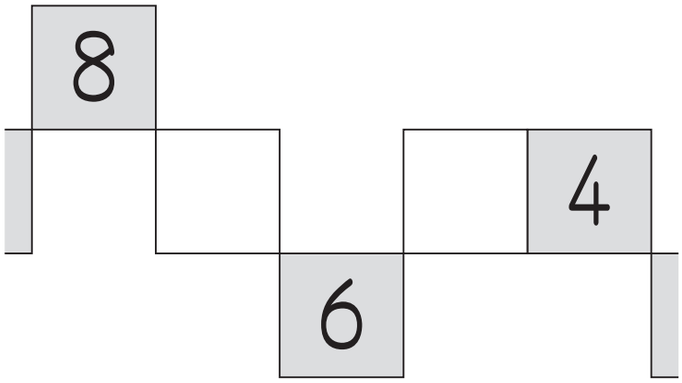

☐ – 2 – ☐ – ☐ – 5 – ☐

JICA_1年_本誌_P002-017.indd 17 2022/02/25 12:49:49