9 - 1 Calculation of Three Numbers

Addition of Three Numbers

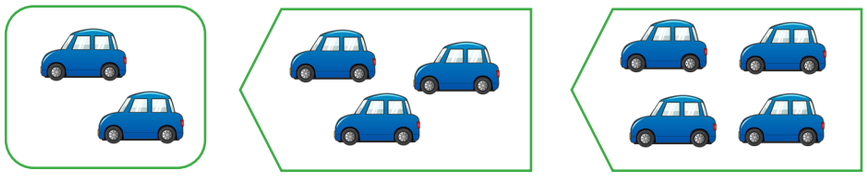

Example How many cars are there altogether?
Write math symbols in the ◯.

There are two cars. Three cars came. Then four cars came.

Math sentence: 2 (+) 3 (+) 4 = 9

Answer: 9 cars

1

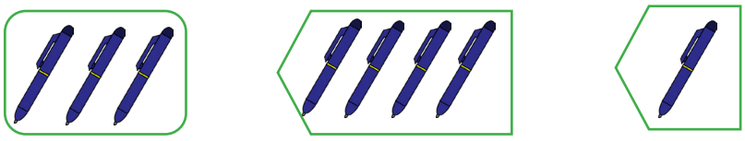

How many pens are there altogether?
Write math symbols in the ◯.

There are three pens. I bought four more pens. I bought one more pen.

Math sentence: 3 ◯ 4 ◯ 1 = 8

Answer: 8 cars

2

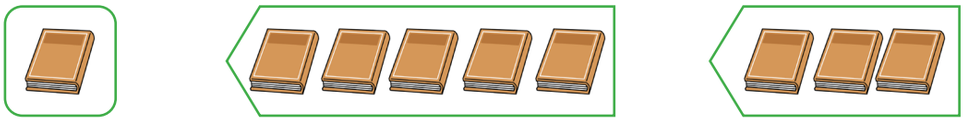

How many books are there altogether? Write math symbols in the ◯ and the answer in the □.

There is a book. I bought five more books. I bought three more books.

Math sentence: 1 ◯ 5 ◯ 3 = □

Answer: □ books

JICA_1年_本誌_P078-087.indd 78 2022/02/25 12:33:26

3

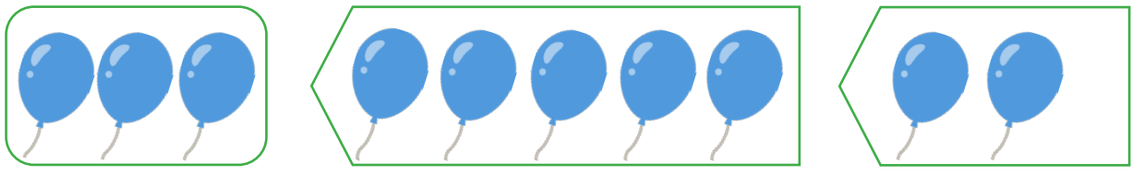

How many balloons are there altogether?
Write it as a math sentence and find the answer.

There are three balloons. | My father gave me five balloons. | My mother gave me two balloons

Math sentence: 3 + 5 + 2 = 10

Answer: 10 balloons

4

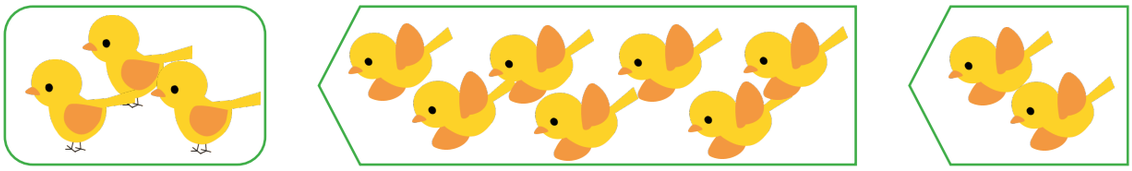

How many birds are there altogether?
Write it as a math sentence and find the answer.

There are three birds. | Seven birds came. | Another two birds came

Math sentence: 3 + 7 + 2 = 12

Answer: 12 birds

5

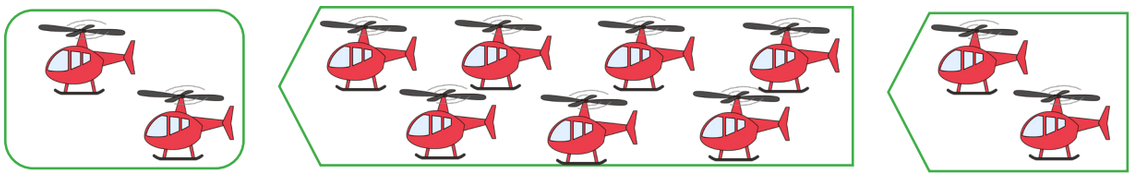

How many helicopters are there altogether?
Write it as a math sentence and find the answer.

There are two helicopters. | Seven helicopters came. | Two more helicopters came.

Math sentence: 2 + 7 + 2 = 11

Answer: 11 helicopters

JICA_1年_本誌_P078-087.indd 79 2022/02/25 12:33:27

9 - 2 Calculation of Three Numbers

Subtraction of Three Numbers

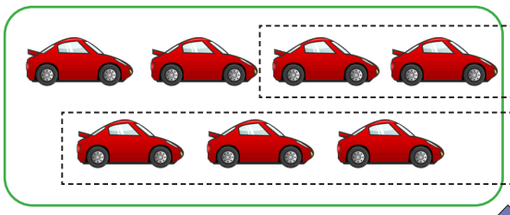

Example How many cars are left?
Write math symbols in the ◯.

There are seven cars.

Two cars drove away.

Then three cars drove away.

Math sentence: 7 (−) 2 (−) 3 = 2

Answer: 2 cars

1

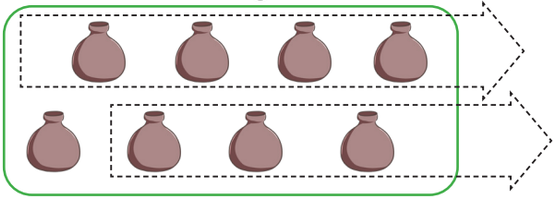

How many vases are left?
Write math symbols in the ◯.

There are eight vases.

Four of them were sold.

Then three of them were sold.

Math sentence: 8 ◯ 4 ◯ 3 = 1

Answer: 1 vase

2

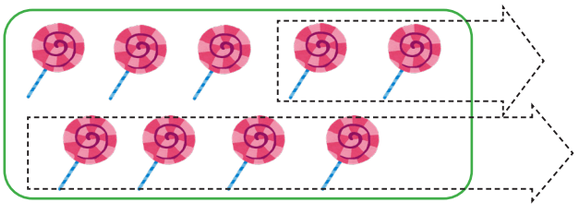

How many candies are left?
Write math symbols in the ◯ and the answer in the □.

There are nine candies.

I ate two candies.

My brothers ate four candies.

Math sentence: 9 ◯ 2 ◯ 4 = □

Answer: □ candies

JICA_1年_本誌_P078-087.indd 80 2022/02/25 12:33:29

3 How many birds are left?

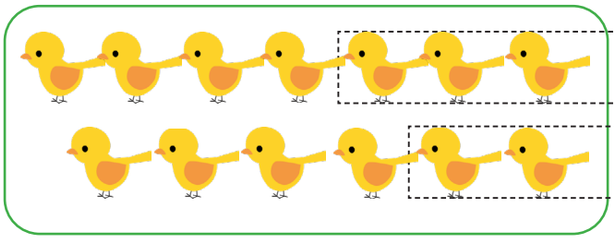

Write it as a math sentence and find the answer.

There are thirteen birds.

Three birds flew away.

Two more birds flew away.

Math sentence: 13 − 3 − 2 = 8

Answer: 8 birds

4 How many ants are there left?

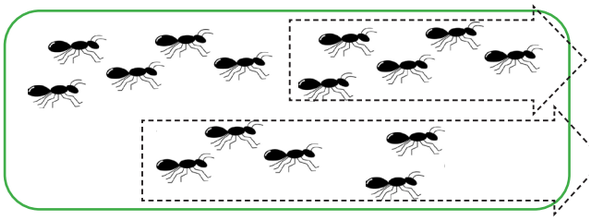

Write it as a math sentence and find the answer.

There are fifteen ants.

Five ants ran away.

Then five more ants ran away.

Math sentence: 15 − 5 − 5 = 5

Answer: 5 ants

5 How many cupcakes are left?

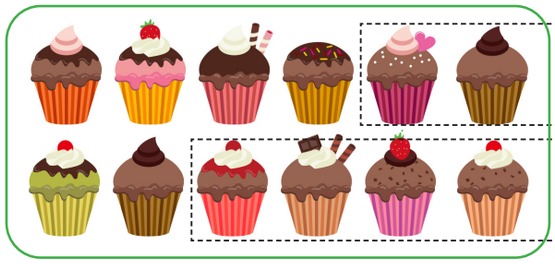

Write it as a math sentence and find the answer.

There are twelve cupcakes.

I ate two cupcakes.

My friends ate four cupcakes.

Math sentence: 12 − 2 − 4 = 6

Answer: 6 cupcakes

JICA_1年_本誌_P078-087.indd 81 2022/02/25 12:33:30

9 - 3 Calculation of Three Numbers

Addition & Subtraction of Three Numbers

Example How many cars are there?
Write math symbols in the ◯.

There are five cars.

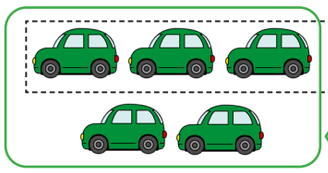

Three cars drove away.

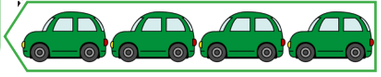

Then four cars came.

Math sentence: 5 − 3 + 4 = 6

Answer: 6 cars

1 How many oranges are there?
Write math symbols in the ◯.

There are six oranges.

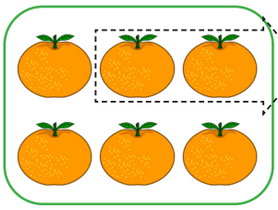

I ate two of them.

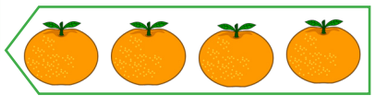

Then I bought four oranges.

Math sentence: 6 ◯ 2 ◯ 4 = 8

Answer: 8 oranges

2 How many tambourines are there?
Write math symbols in the ◯ and the answer in the □.

There were ten tambourines in the shop.

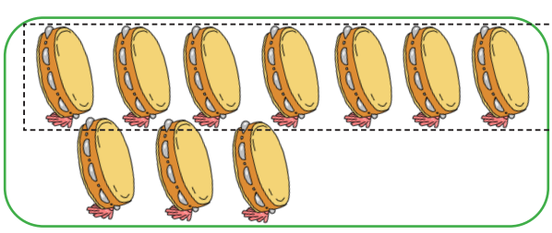

Seven of them were sold.

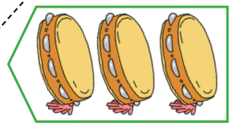

The shop purchased three tambourines.

Math sentence: 10 ◯ 7 ◯ 3 = □

Answer: □ tambourines

JICA_1年_本誌_P078-087.indd 82 2022/02/25 12:33:32

3 How many erasers are there?

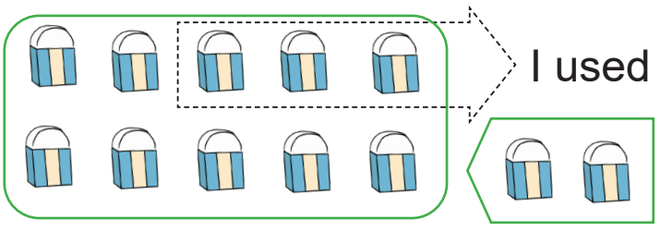

Write it as a math sentence and find the answer.

I had ten erasers.

I used three of them.

Then I bought two erasers.

Math sentence: 10 − 3 + 2 = 9

Answer: 9 erasers

4 How many birds are there?

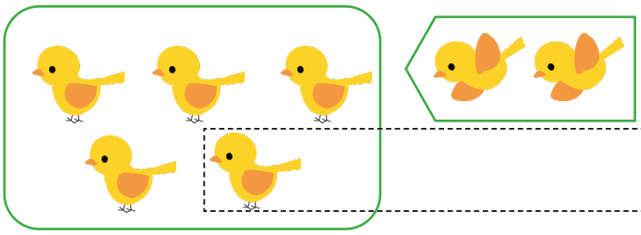

Write it as a math sentence and find the answer.

There are five birds.

Two birds came

One bird flew away.

Math sentence: 5 + 2 − 1 = 6

Answer: 6 birds

5 How many cactus plants are there?

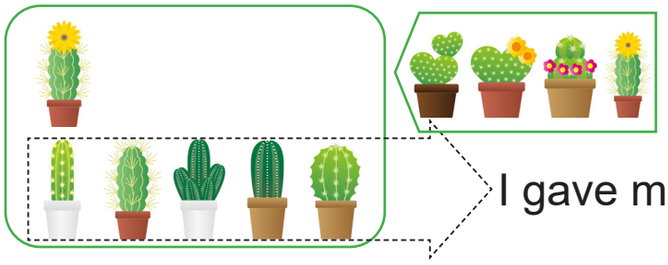

Write it as a math sentence and find the answer.

There are six cactus plants.

I bought four cactus plants.

I gave my friends five cactus plants.

Math sentence: 6 + 4 − 5 = 5

Answer: 5 cactus plants

JICA_1年_本誌_P078-087.indd 83 2022/02/25 12:33:33

9 - 4 Calculation of Three Numbers

Calculation of Three Numbers

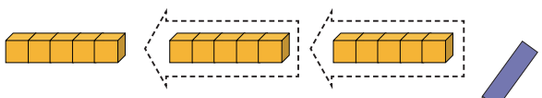

Example Find the answers and write them in the □.

1.

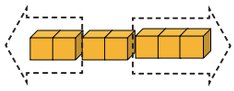

5 + 5 + 5 = 15

2. 7 − 3 − 2 = 2

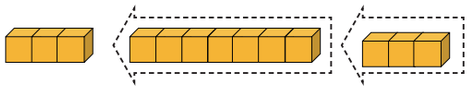

Find the answers and write them in the □.

1. 3 + 7 + 3 = □
2. 14 − 4 − 3 = □
3. 9 + 1 + 2 = □
4. 7 − 3 − 2 = □
5. 6 + 4 + 5 = □
6. 9 − 1 − 2 = □

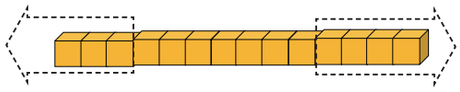

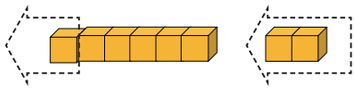

7. 6 + 2 − 1 = □
8. 12 − 2 + 6 = □
9. 8 + 2 − 6 = □
10. 10 − 7 + 2 = □
11. 5 + 5 − 7 = □
12.

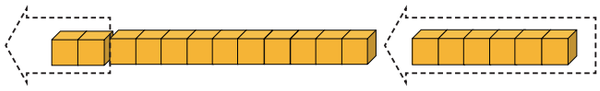

16 − 6 + 3 = □

JICA_1年_本誌_P078-087.indd 84 2022/02/25 12:33:36

9 - 5 Calculation of Three Numbers

Making Questions (1)

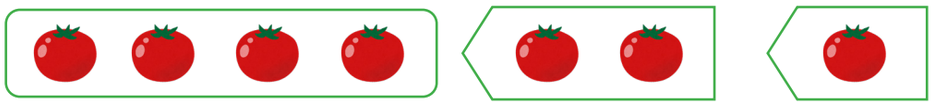

Example Make a question by looking at the picture.

4 + 2 + 1 = 7

I have four tomatoes. My mother gave me two tomatoes. My father also gave me one tomato. How many tomatoes do I have now?

Make questions by looking at the pictures.

1

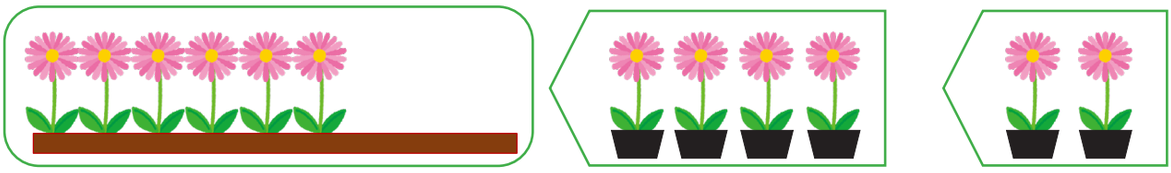

6 + 4 + 2 = 12

Six flowers are planted in my garden. I bought another four flowers. Then my friends gave me two flowers. How many flowers are there?

2

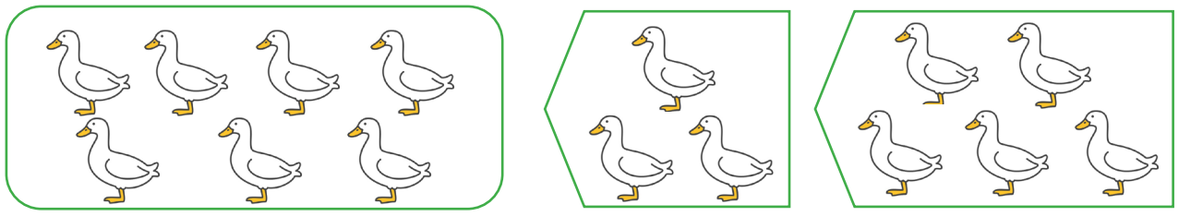

7 + 3 + 5 = 15

There are seven ducks. Three ducks came. Then another five ducks came. How many ducks are there?

JICA_1年_本誌_P078-087.indd 85 2022/02/25 12:33:37

9 - 6 Calculation of Three Numbers

Making Questions (2)

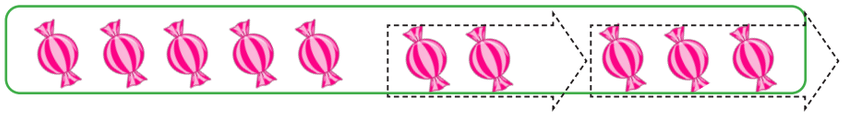

Example Make a question by looking at the picture.

10 − 3 − 2 = 5

I had 10 pieces of candy. I gave my brother three of them. Then I gave my sister two of them. How many pieces of candy are left?

Make questions by looking at the pictures.

1

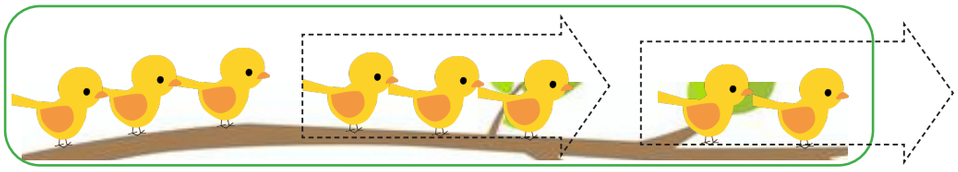

8 − 2 − 3 = 3

There were eight birds in the tree. Two birds flew away. Then three more birds flew away. How many birds are left?

2

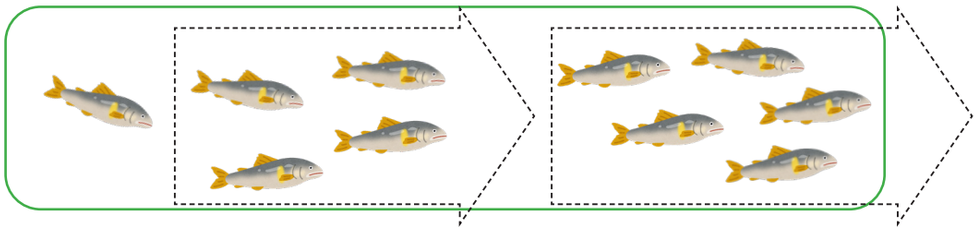

10 − 5 − 4 = 1

There are ten fish. Five of them swam away. Then four more of them swan away. How many fish are left?

JICA_1年_本誌_P078-087.indd 86 2022/02/25 12:33:39

9 - 7 Calculation of Three Numbers

Review

1 Find the answers and write them in the □.

1. 8 + 2 + 9 = □
2. 10 + 1 + 3 = □
3. 15 − 5 − 3 = □
4. 13 − 3 − 8 = □
5. 12 + 3 − 2 = □
6. 11 + 4 − 3 = □
7. 16 − 6 + 3 = □
8. 14 − 4 + 7 = □
9. 10 − 7 + 2 = □
10. 9 − 6 + 5 = □
11. 8 − 3 + 5 = □
12. 9 − 6 + 9 = □

2

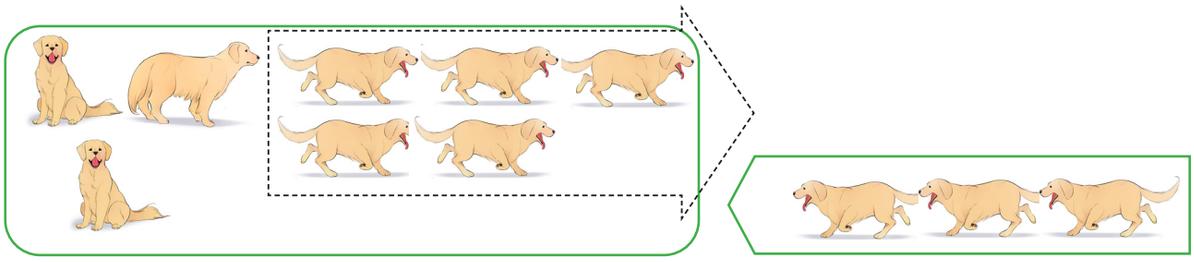

Make a question by looking at the picture.

8 − 5 + 3 = 6

There were eight dogs in the park. Five of them ran away. Then three of them came back. How many dogs are left?

JICA_1年_本誌_P078-087.indd 87 2022/02/25 12:33:40