12 - 1 How to Compare (Length)

Which One is Longer? (1)

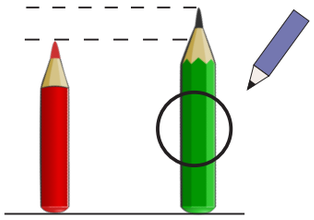

Example Circle the longer one.

1 Circle the longer one.

1

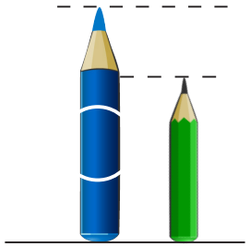

2

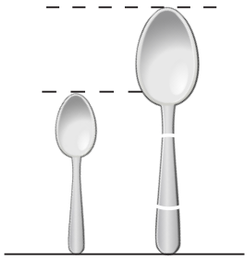

3

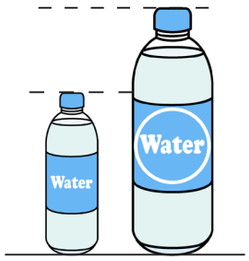

4

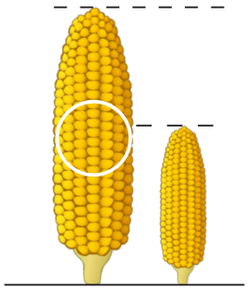

5

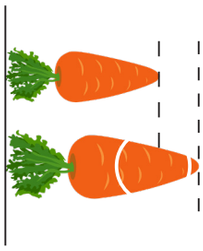

6

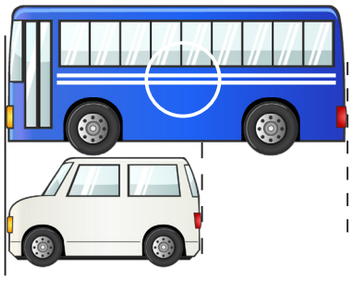

JICA_1年_本誌_P106-113.indd 106 2022/02/25 12:28:32

2 Circle the longer one.

1

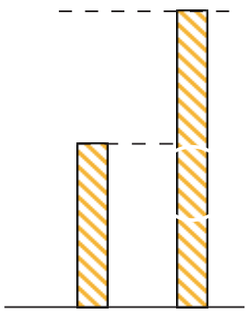

2

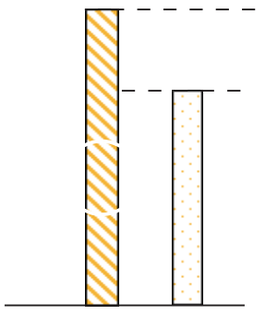

3

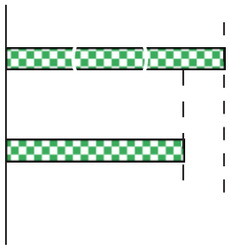

4

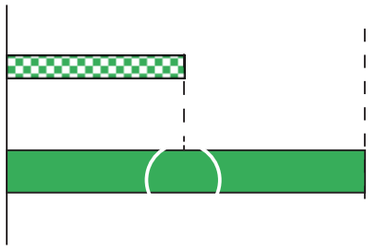

Example 2 Circle the longer one.

(a)

(b)

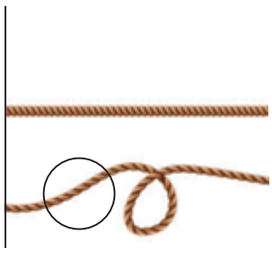

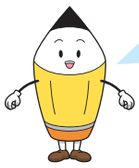

Make sure to align the end of objects and make them straight.

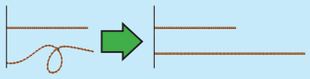

3 Circle the longer one.

1

(a)

(b)

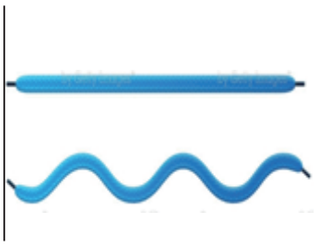

2

(a)

(b)

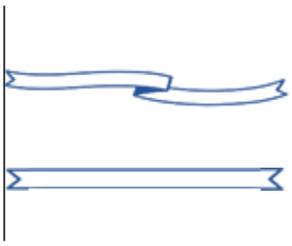

JICA_1年_本誌_P106-113.indd 107 2022/02/25 12:28:34

12 - 2 How to Compare (Length)

Which One is Longer? (2)

Example Compare the two **sides**. Which one is longer?

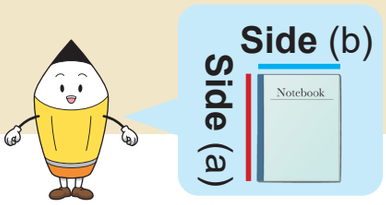

1 (a)

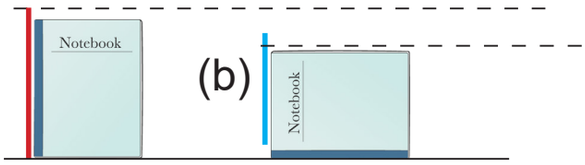

(a) is longer.

2 (b)

(a)

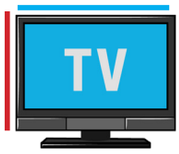

Side (a)
Side (b)

(b) is longer.

1 Compare the two sides. Which one is longer?

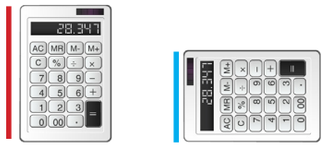

1 (a) (b)

is longer.

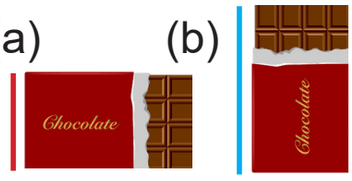

2 (a) (b)

is longer.

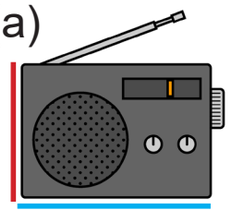

3 (a)

Side (a)
Side (b)

(b)

is longer.

JICA_1年_本誌_P106-113.indd 108 2022/02/25 12:28:35

12 - 3 How to Compare (Length)

Which One is Longer? (3)

Example Which row is the longest?

(a)

(b)

(c)

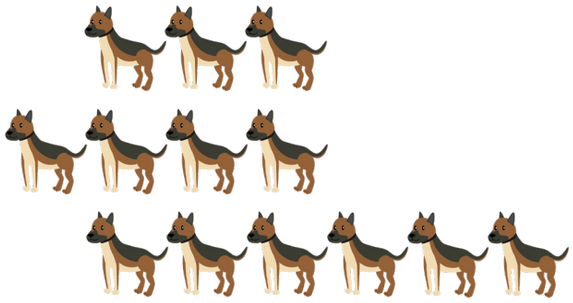

(c) is the longest.

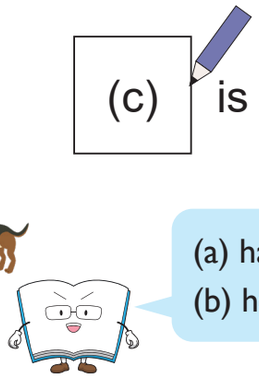

Which row is the longest?

1

(a)

(b)

(c)

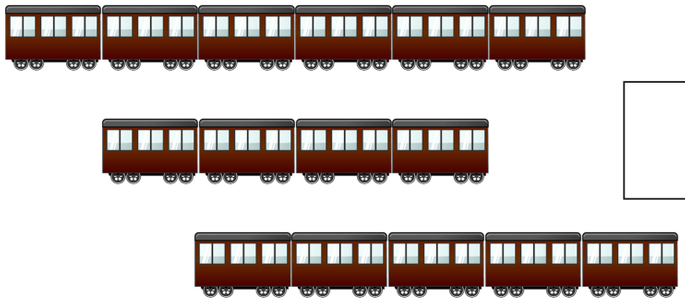

☐ is the longest.

2

(a)

(b)

(c)

(d)

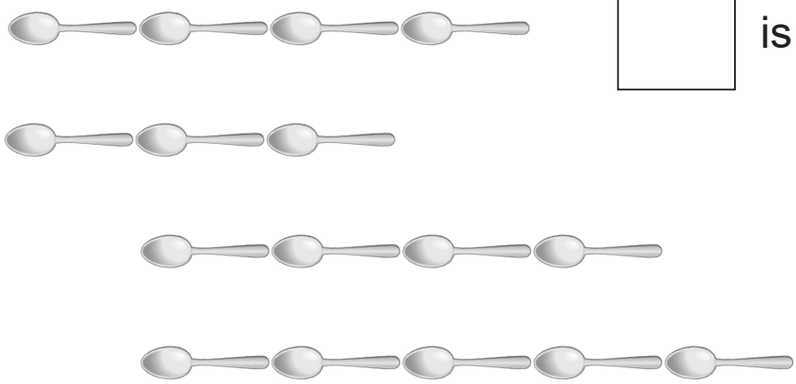

☐ is the longest.

JICA_1年_本誌_P106-113.indd 109 2022/02/25 12:28:38

12 - 4 How to Compare (Length)

Which One is Longer? (4)

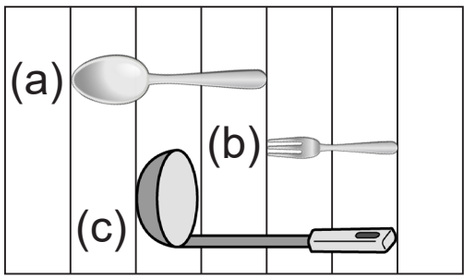

Example Measure the length by counting the number of scales.

(a) is 3 scales.

(b) is 2 scales.

(c) is 4 scales.

(c) is the longest.

1

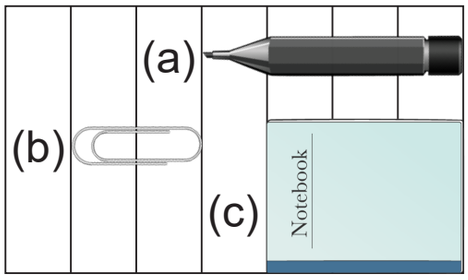

Measure the length by counting the number of scales.

(a) is ☐ scales.

(b) is ☐ scales.

(c) is ☐ scales.

☐ is the longest.

2

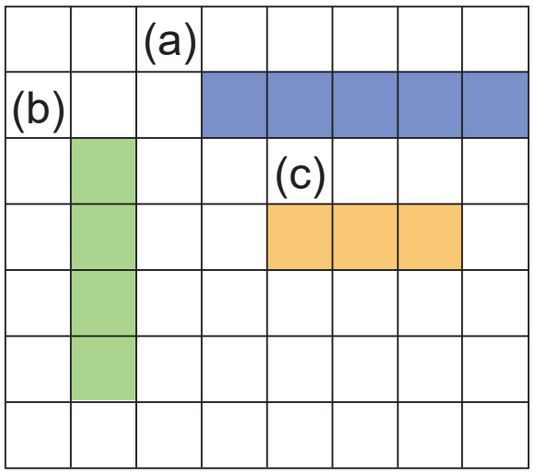

Measure the length by counting the number of squares.

(a) is ☐ squares.

(b) is ☐ squares.

(c) is ☐ squares.

☐ is the shortest.

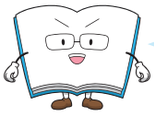

The opposite word of long is short.

JICA_1年_本誌_P106-113.indd 110 2022/02/25 12:28:38

12 - 5 How to Compare (Length)

Which One is Longer? (5)

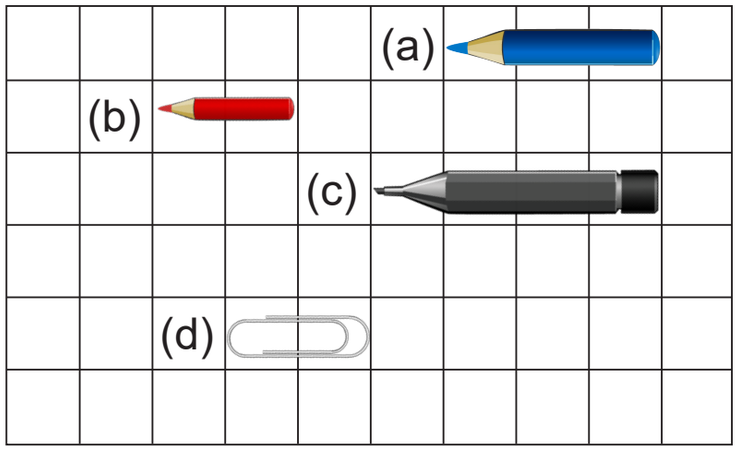

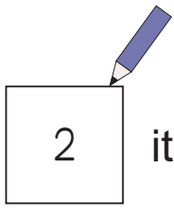

Example Compare the lengths.
How many items are the same length?

2 items.

Compare the lengths. How many items are the same length?

1

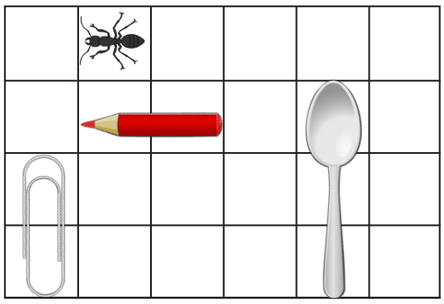

items.

2

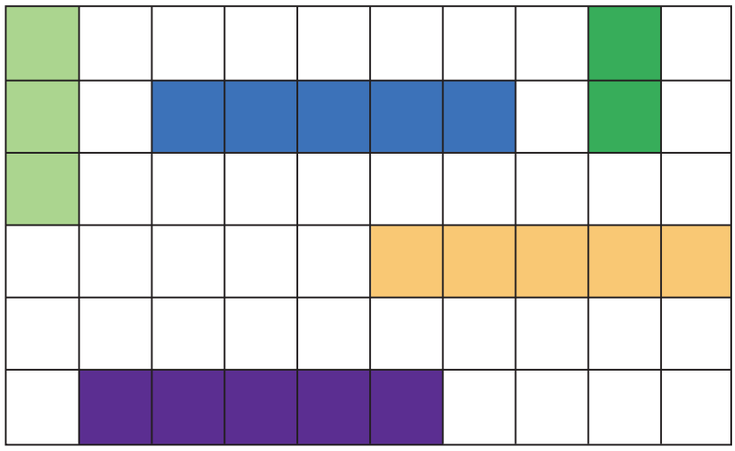

items.

JICA_1年_本誌_P106-113.indd 111 2022/02/25 12:28:39

12 - 6 How to Compare (Length)

Review

1 Circle the longer one.

1

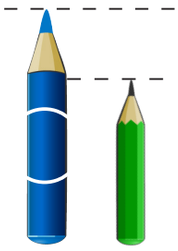

2

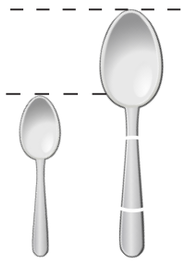

3

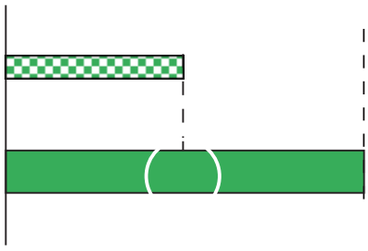

4

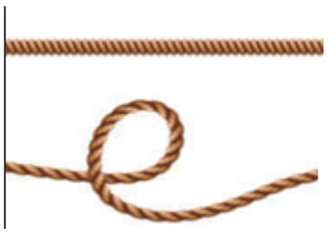

2 Compare the two sides. Which one is longer?

1

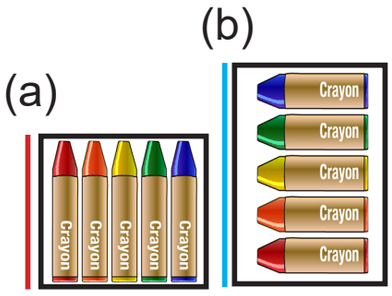

☐ is longer.

2

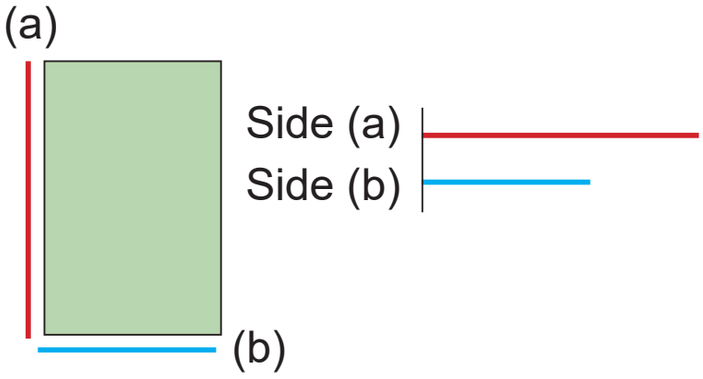

☐ is longer.

JICA_1年_本誌_P106-113.indd 112 2022/02/25 12:28:39

3 Which row is the longest?

(a) 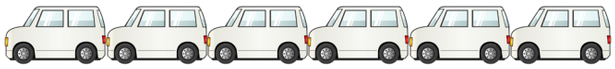

(b) 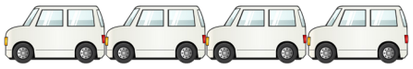

(c) 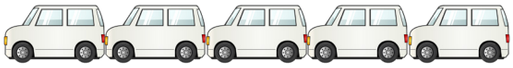

[ ] is the longest.

4 Compare the lengths.

1

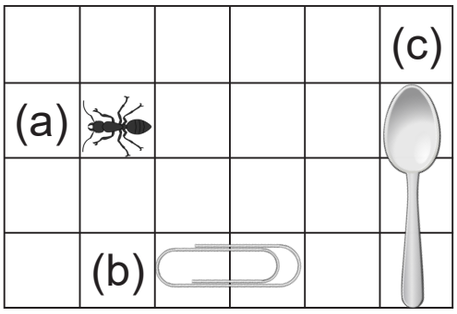

(b) is longer than [ ].

[ ] is the longest.

2

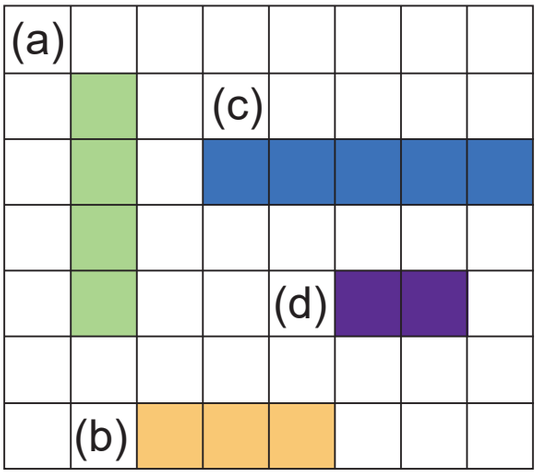

[ ] is the longest.

[ ] is the shortest.

(b) is [ ] than (d).

(a) is [ ] than (c).

JICA_1年_本誌_P106-113.indd 113 2022/02/25 12:28:41