1 - 1 Tables and Graphs

Let's Make a Table and Draw a Graph

Example 1

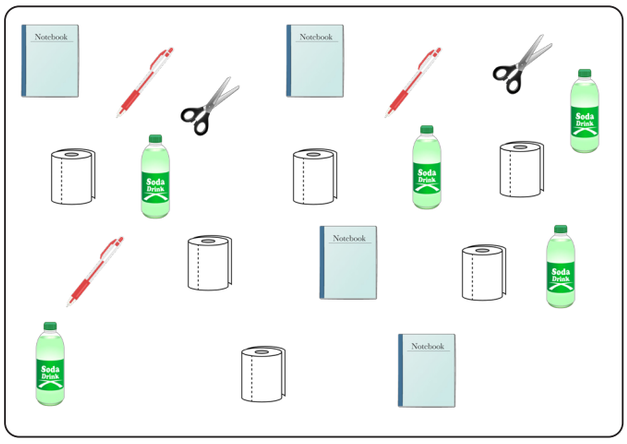

List the number of items a shop sells.

1.

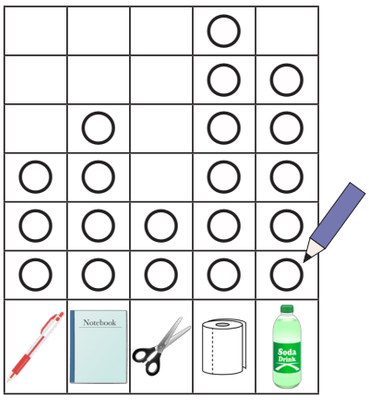

Tally them on the graph using a ◯.

2. Fill the numbers in the table.

Name	Pen	Notebook	Scissors	Toilet roll	Soda
Number	3	4	2	6	5

1

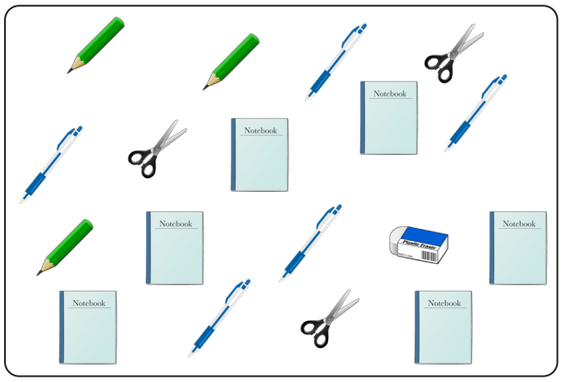

List the number of stationaries you have.

1.

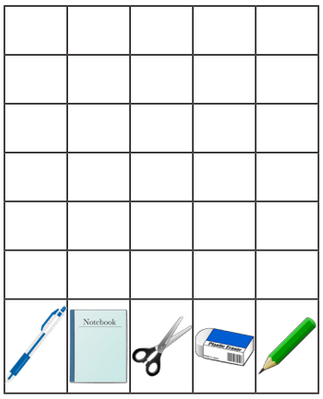

Tally them on the graph using a ◯.

2. Fill the numbers in the table.

Name	Pen	Notebook	Scissors	Eraser	Pencil
Number					

JICA_2年_本誌_P002-019.indd 2 2022/02/25 13:54:10

Example 2

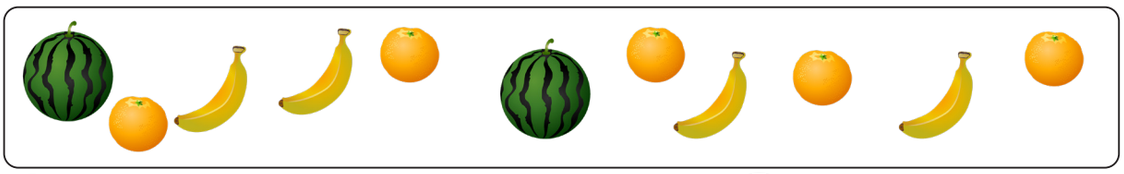

List the number of fruits you have.

1 Tally them on the graph using a ◯.

Watermelon	○	○			
Orange	○	○	○	○	○
Banana	○	○	○	○	

2 Fill the numbers in the table.

Name of fruits	Number of fruits
Watermelon	2
Orange	5
Banana	4

2 List the number of vegetables you have.

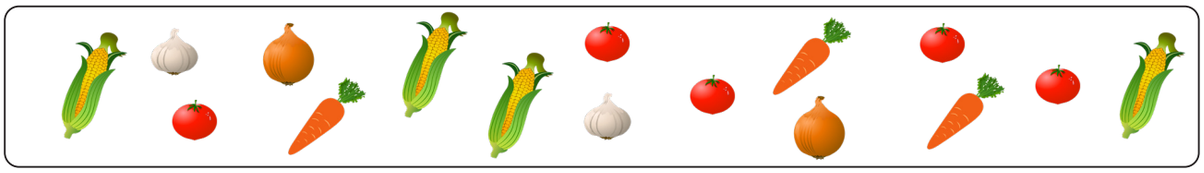

1 Tally them on the graph using a ◯.

Maize					
Garlic					
Tomato					
Onion					
Carrot					

2 Fill the numbers in the table.

Name of vegetables	Number of vegetables
Maize	
Garlic	
Tomato	
Onion	
Carrot	

JICA_2年_本誌_P002-019.indd 3 2022/02/25 13:54:12

1 - 2 Tables and Graphs

Finding What a Graph Shows

Example Find out what kind of fruits your classmates like.

Banana	○	○	○	○	○
Mango	○	○	○	○	
Orange	○	○	○		
Pineapple	○				
Watermelon	○	○			

Name	Number
Banana	5
Mango	4
Orange	3
Pineapple	1
Watermelon	2

1. What is the most popular fruit?

Banana

2. What is the difference between the number of mangoes and pineapples?

3

1 Find out what kind of vehicles are there in town.

Bicycle	○	○	○	○	○
Bus	○	○	○		
Truck	○	○			
Motorbike	○	○	○		
Tractor	○				

Name	Number
Bicycle	5
Bus	3
Truck	2
Bike	3
Tractor	1

1. What is the most common vehicle in the town?

2. What is the difference between the number of buses and tractors?

JICA_2年_本誌_P002-019.indd 4 2022/02/25 13:54:14

2 Find out what kind of vegetables are sold in a store.

Cucumber	○	○	○	○	○					
Potato	○	○								
Cabbage	○	○	○							
Tomato	○	○	○	○	○	○	○	○		
Onion	○	○	○	○	○	○	○	○	○	○

Name	Number
Cucumber	5
Potato	2
Cabbage	3
Tomato	8
Onion	10

1. How many cabbages are on sale?

2. What vegetable is there the most of ?

3. What vegetable is there the least of ?

4. What is the difference between the number of potatoes and tomatoes?

5. What is the difference between the number of potatoes and cucumbers?

JICA_2年_本誌_P002-019.indd 5 2022/02/25 13:54:14

1 - 3 Tables and Graphs

Review

1

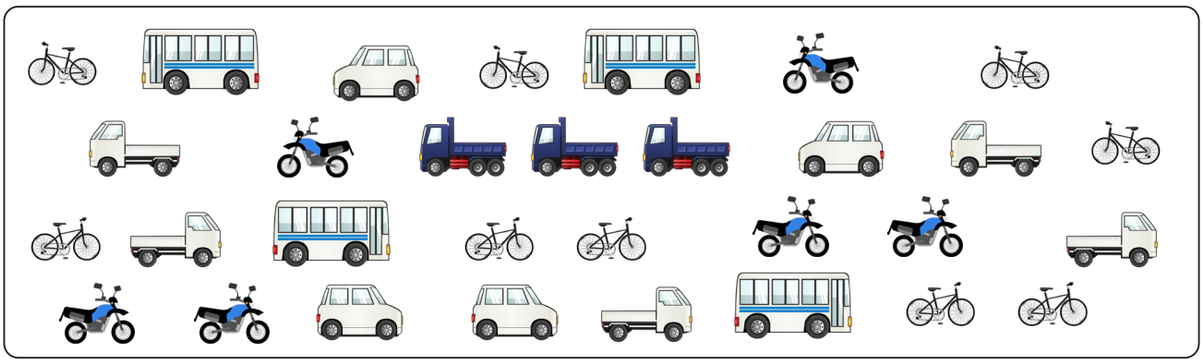

List the number of vehicles observed in town.

1 Tally them on the graph using a ◯.

Bicycle										
Bus										
Truck										
Motorbike										
Passenger car										
Dump truck										

2 Fill the numbers in the table.

Name of vehicles	Number of vehicles
Bicycle	
Bus	
Truck	
Motorbike	
Passenger car	
Dump truck	

2 Find out what kind of subjects are popular in your class.

Language	○	○	○	○	○						
Social studies	○	○	○	○	○	○	○				
Mathematics	○	○	○	○	○	○	○	○	○		
Science	○	○	○	○	○	○					
Second language	○	○	○								

JICA_2年_本誌_P002-019.indd 6 2022/02/25 13:54:16

Name of subjects	Number of students
Language	5
Social studies	7
Mathematics	9
Science	6
Second language	3

1. How many students like Social studies?

2. What subjects do 5 students like?

3. What is the most popular subject in the class?

3 Find out what kind of snacks your classmates have.

Candy	○	○			
Cookies	○	○	○		
Chocolate	○	○	○	○	○
Donuts	○	○			

Name of snacks	Number of snacks
Candy	2
Cookies	3
Chocolate	5
Donuts	2

1. Which snack has the same number of snacks as candy?

2. How many more cookies do you need to have the same number as chocolate?

JICA_2年_本誌_P002-019.indd 7 2022/02/25 13:54:17